2017 Kansas State FFA CDE Agronomy Event – Lab Practical

2017 KANSAS STATE CDE AGRONOMY EVENT
LABORATORY PRACTICAL

Contestant # _____ **Name** KEY **Score** _____

PRINT OR WRITE LEGIBLY (4 points each)

1. a. coleoptile b. hypocotyl
2. yellow nutsedge
3. D. Iron
4. D
5. a. flowering b. boot
6. C. wheat scab
7. D. alfalfa weevil
8. C. sidewall compaction
9. common ragweed
10. a. C b. B
11. B. bacterial blight of soybean
12. A. rhizome
13. E. aphid
14. B. prussic acid poisoning
15. a. little bluestem b. rye
16. E.
17. yellow foxtail
18. 4
19. a. CAUTION b. 3
20. a. 0.2 gpm b. 46°
21. silt loam
22. B. simple, opposite
23. B. barley yellow dwarf virus
24. a. V3 b. V1
25. B. TIR1 Auxin receptor (dicamba)
26. E. European corn borer
27. C. Fusarium stalk rot
28. C. they are all noxious
29. a. B. raceme b. D. silque
30. cotton picker
31. C. pinnate
32. E. all of the above
33. E. mesocotyl
34. a. R1 silking b. R5 or R6 beg. seed full seed
35. rotary hoe
36. cocklebur (common cocklebur)
37. C. (soil C)
38. E. keel (2 pt)

PLANT STRUCTURE - SEEDLINGS

1.

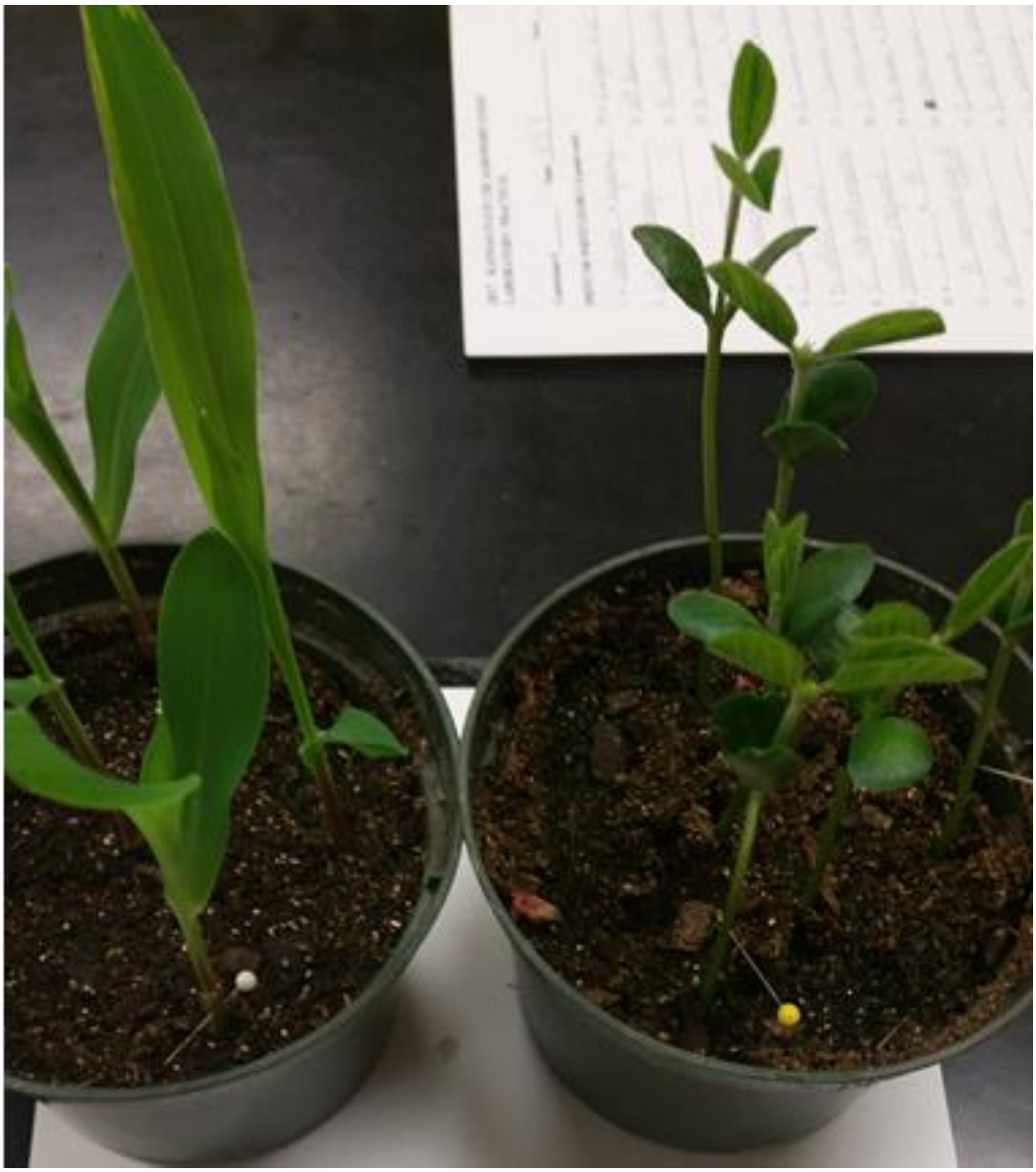

TWO PARTS Use the seedlings shown to identify the parts marked by the pins.

   a. The structure marked by the WHITE pin on the corn: _____.

   b. The structure marked by the YELLOW pin on soybean: _____.

   Word bank for this question:

   radicle, cotyledon, hypocotyl, endosperm, coleoptile, mesocotyl, first true leaf

   List both answers in correct order.

VEGETATIVE WEED ID

2.

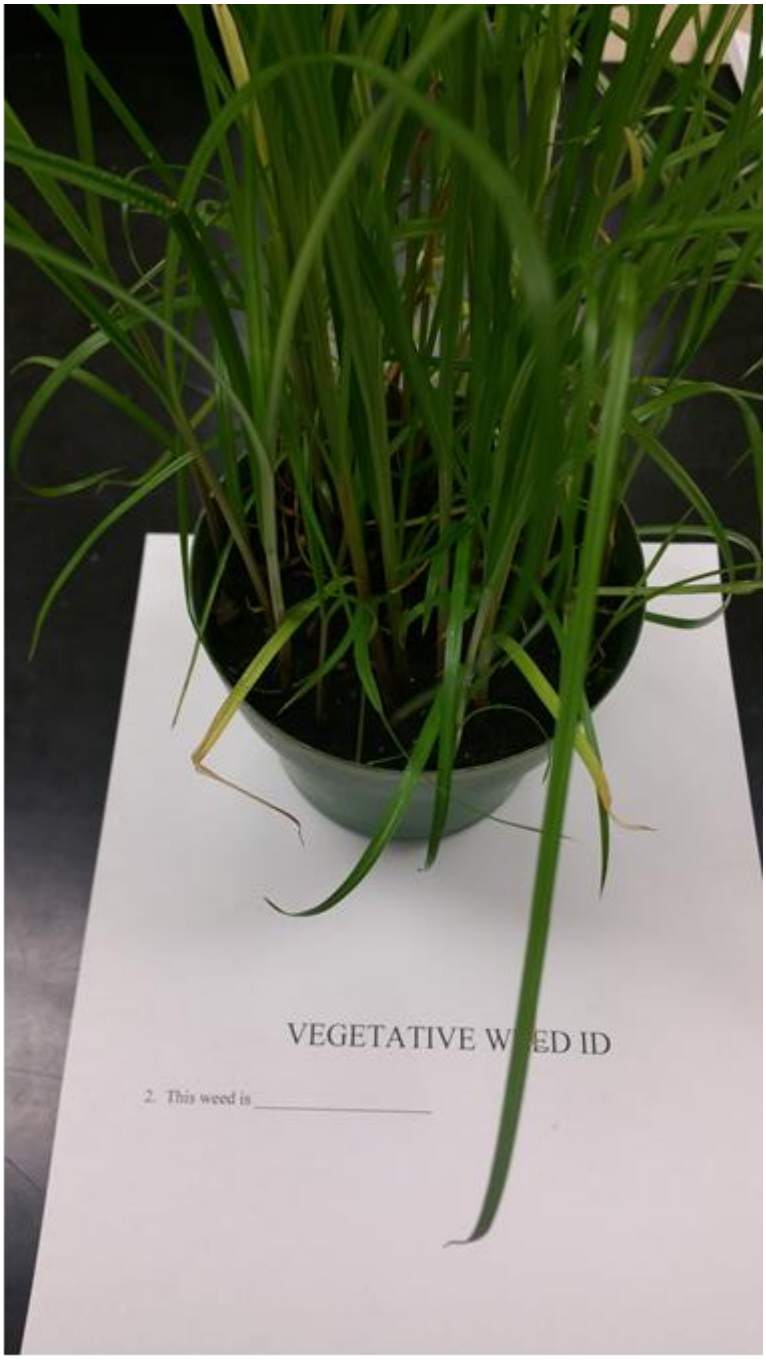

This weed is _____

NUTRIENT DEFICIENCY

3.

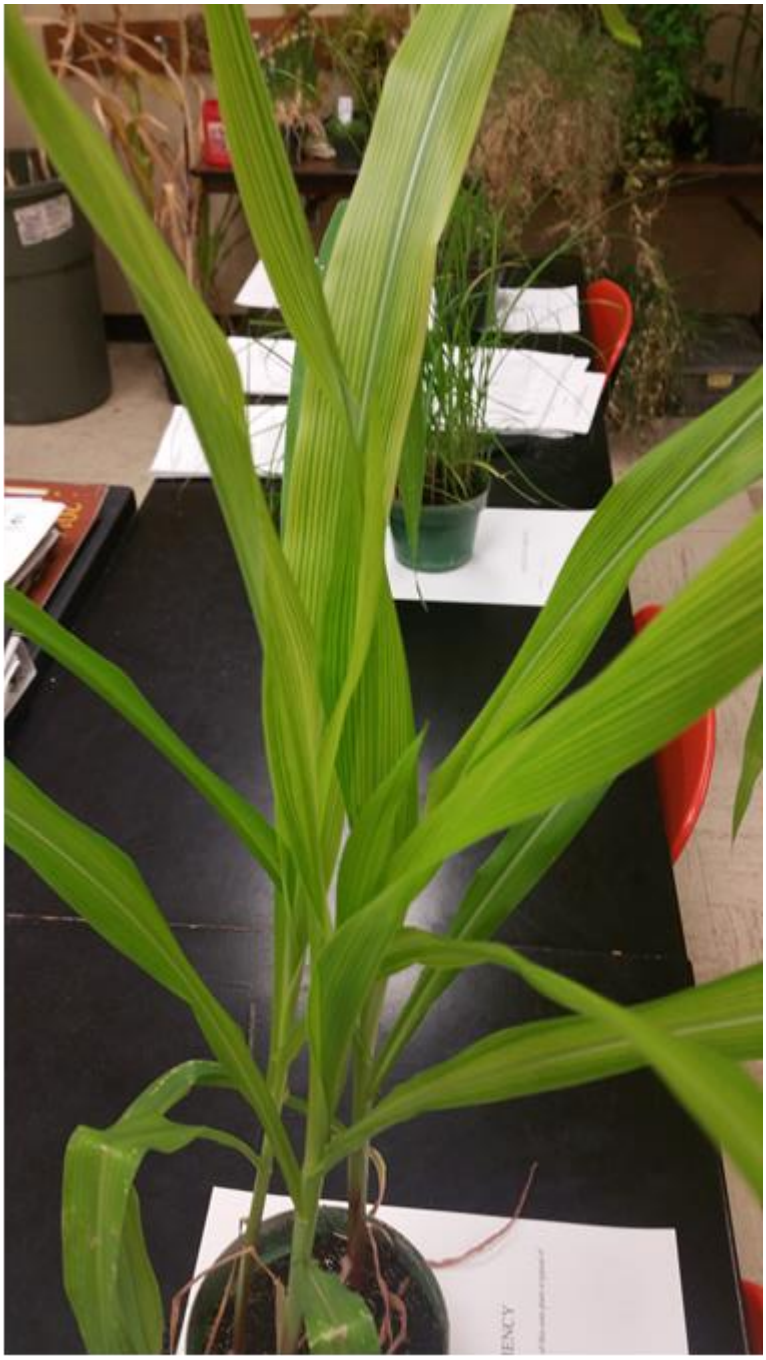

The interveinal chlorotic stripes on the upper leaves of this corn plant is typical of the following nutrient deficiency:
   A) Nitrogen
   B) Potassium
   C) Phosphorus
   D) Iron
   E) Sulfur

FERTILIZERS

4.

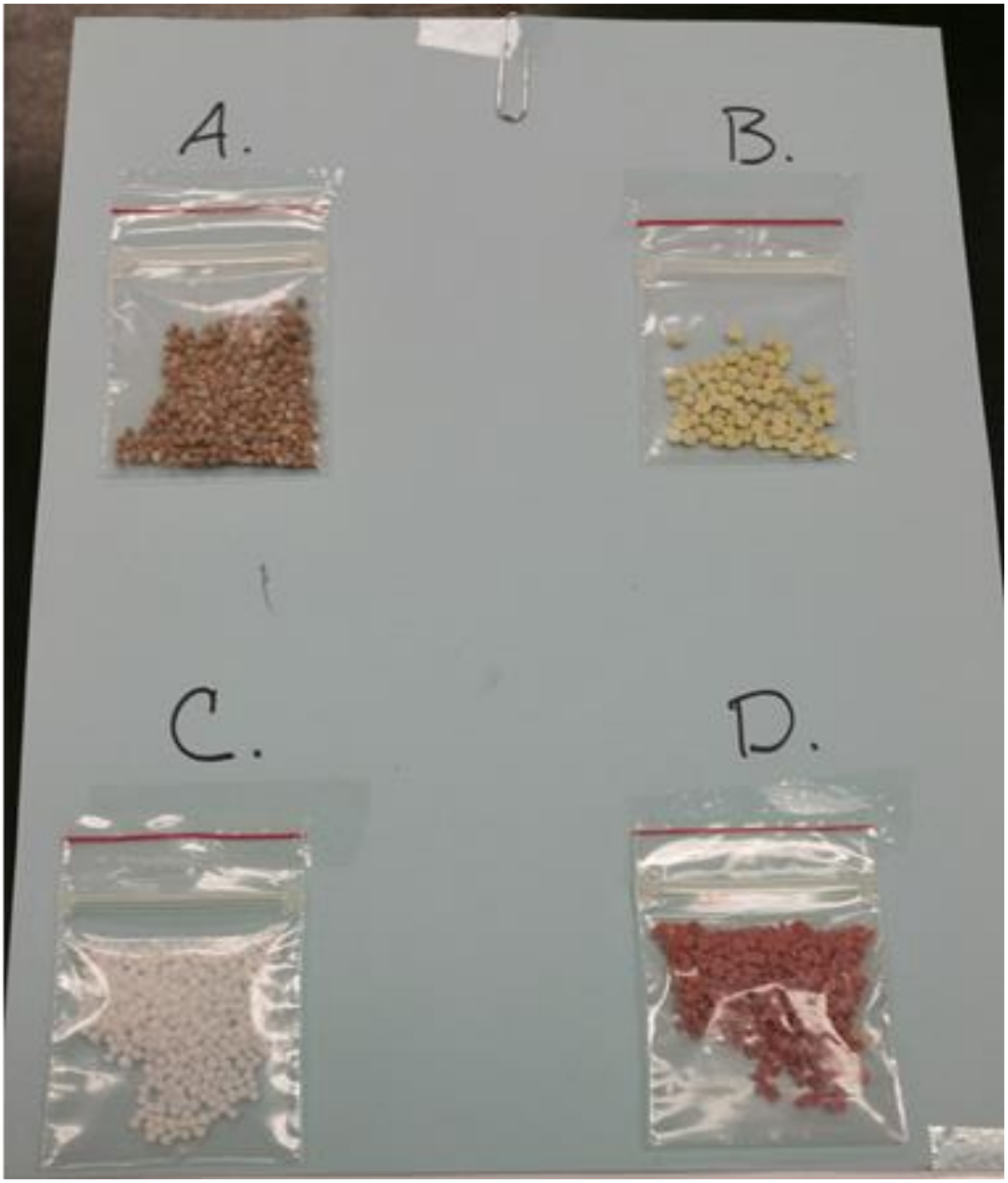

Which is of the above fertilizers is the potassium (K) source?

ANSWER: A, B, C, or D

CROP GROWTH AND DEVELOPMENT

5.

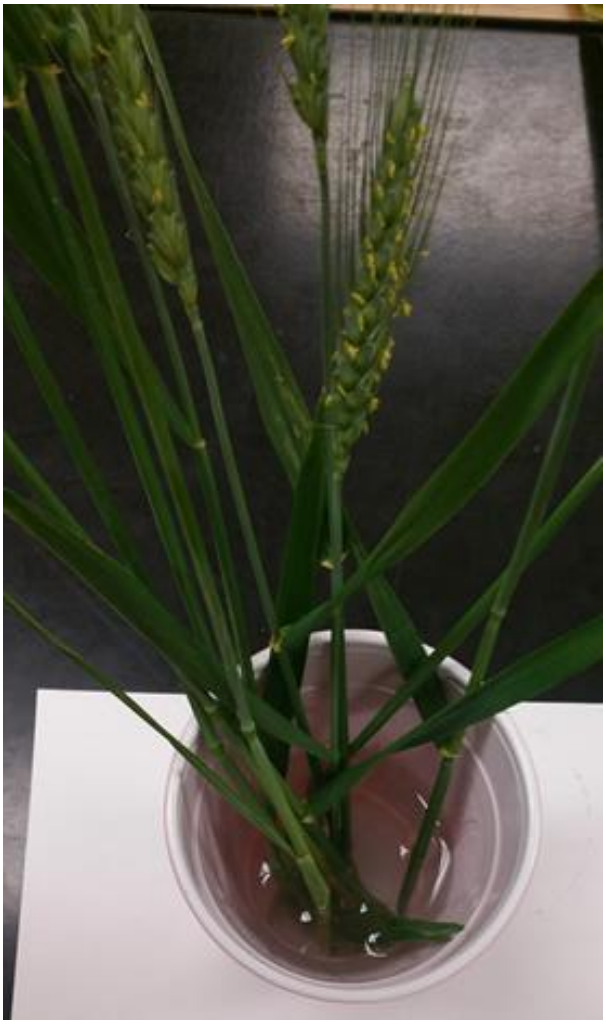

TWO PARTS. For wheat and sorghum, crop developmental stages are generally defined using descriptive terms. For the plants on display, give the closest descriptive developmental stage.

   Word bank for this question: tillering, jointing, heading, first hollow stem, boot, growing point differentiation, flag leaf emergence, milk, flowering, soft dough, hard dough, physiological maturity

   a. The descriptive stage for the wheat plants is: _____.

   b. The descriptive stage for the sorghum plant is:_____.

   List both answers in correct order.

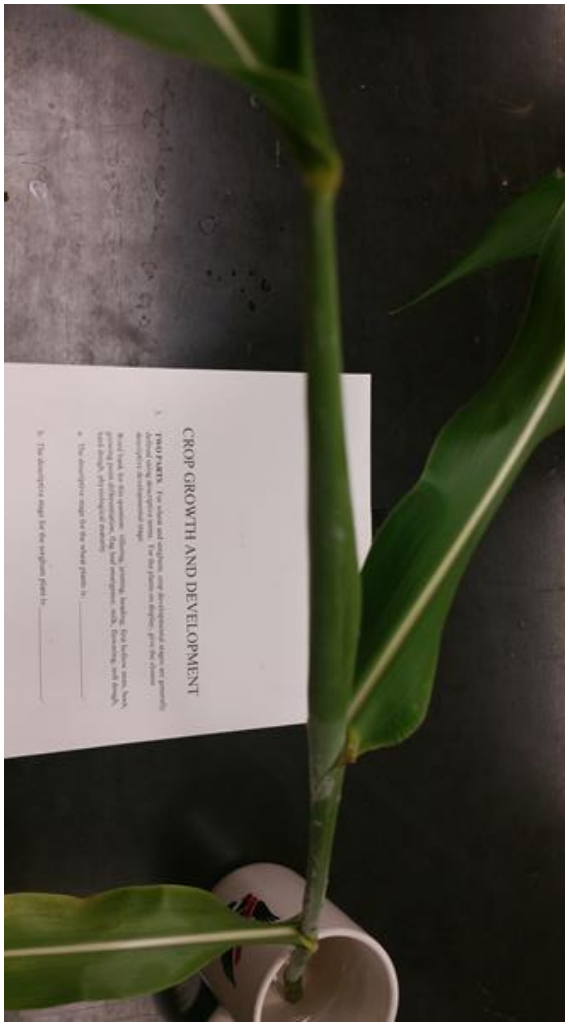

CROP DISEASE

6.

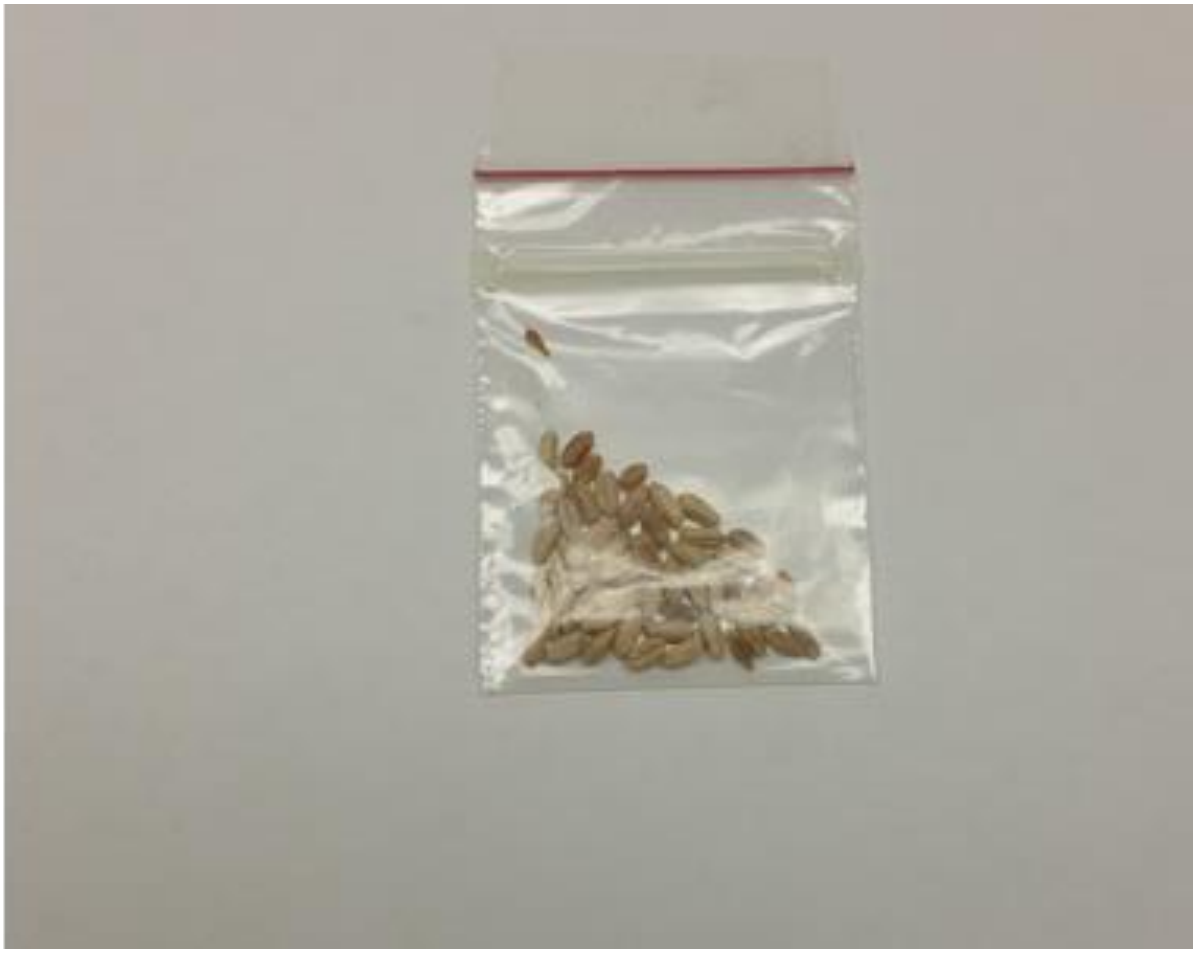

This seed disease is:

A) blacktip of wheat
B) blue eye mold
C) wheat scab
D) ergot of wheat
E) loose smut of wheat
F) wheat streak mosaic virus

CROP INSECT

Also see larval form and injury symptoms on the plants provided

7.

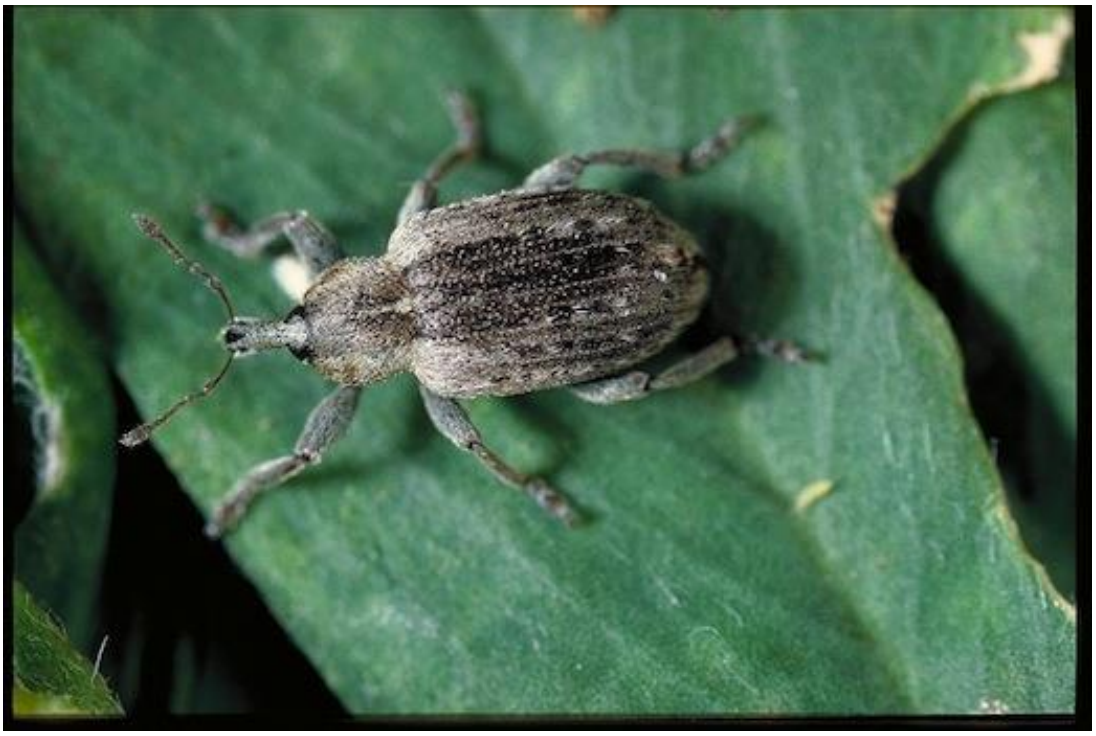

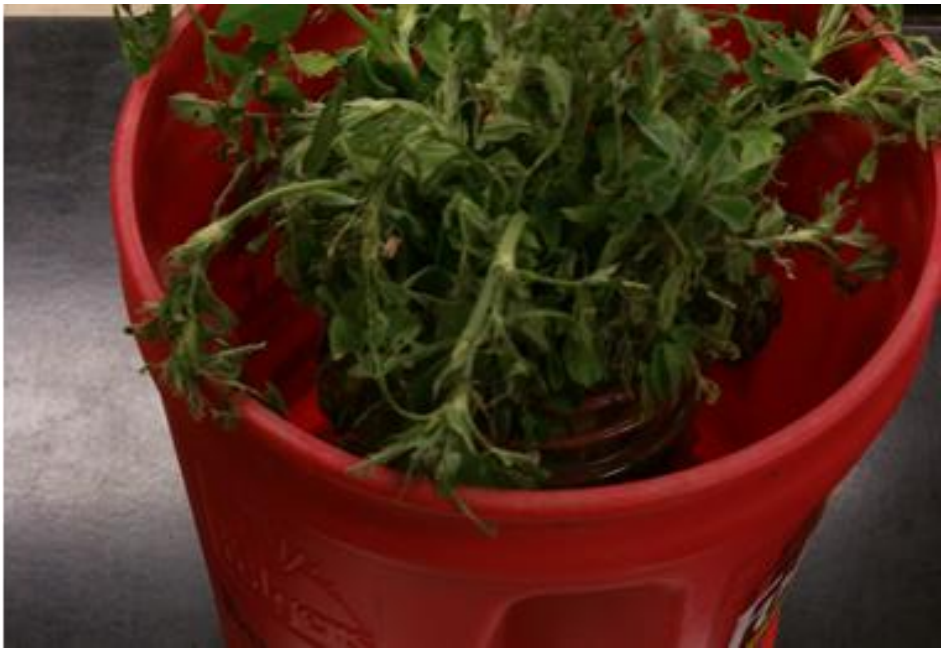

This insect is:

A) stinkbug
B) lady beetle
C) blister beetle
D) alfalfa weevil
E) bean leaf beetle
F) chinch bug

CROP MANAGEMENT PROBLEM

8.

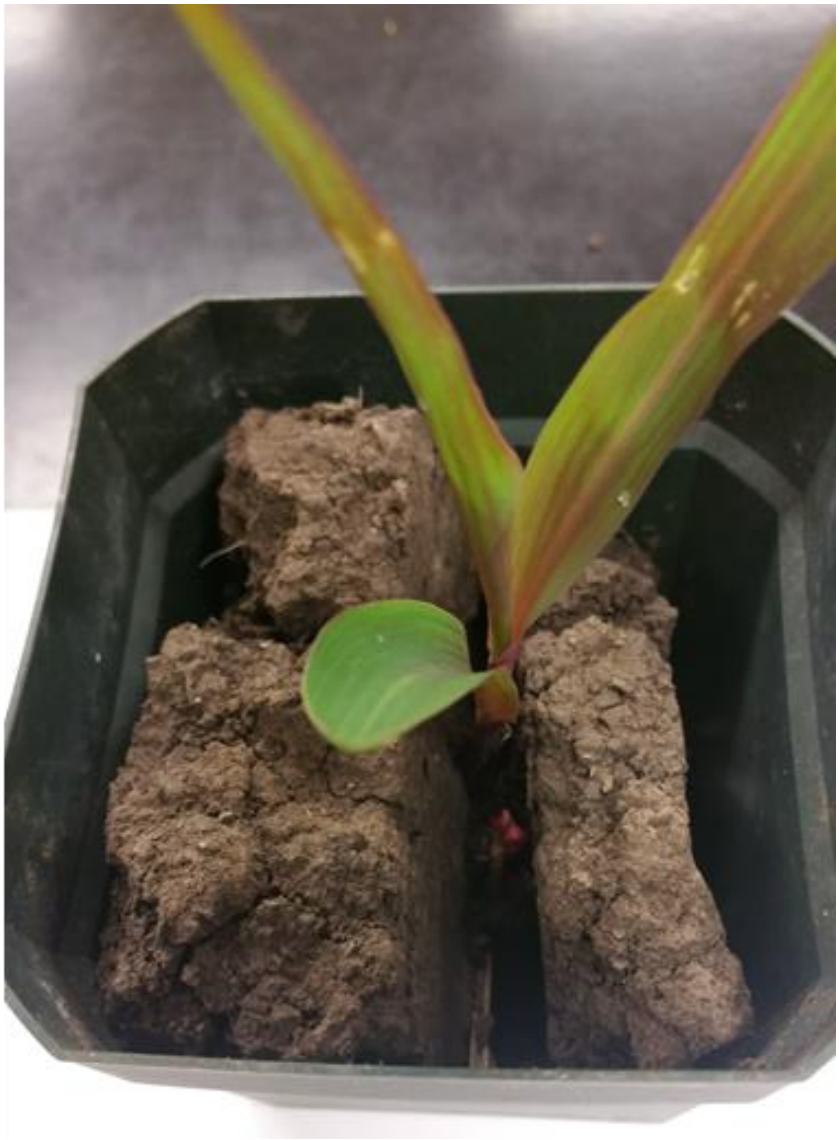

This corn seedling was dug up and placed in the pot with the surrounding soil just as it appeared in the field. What is a production problem that is demonstrated by this display?

A. planted too shallow and will not likely develop a good crown root system
B. planted too deep and will not likely develop a good crown root system
C. planted in too wet soil causing side-wall compaction that roots may not penetrate
D. planted with a planter that did not have a good closing wheel to cover the seed
E. planted with a planter that did not have good down pressure to keep it in the soil

VEGETATIVE WEED ID

9.

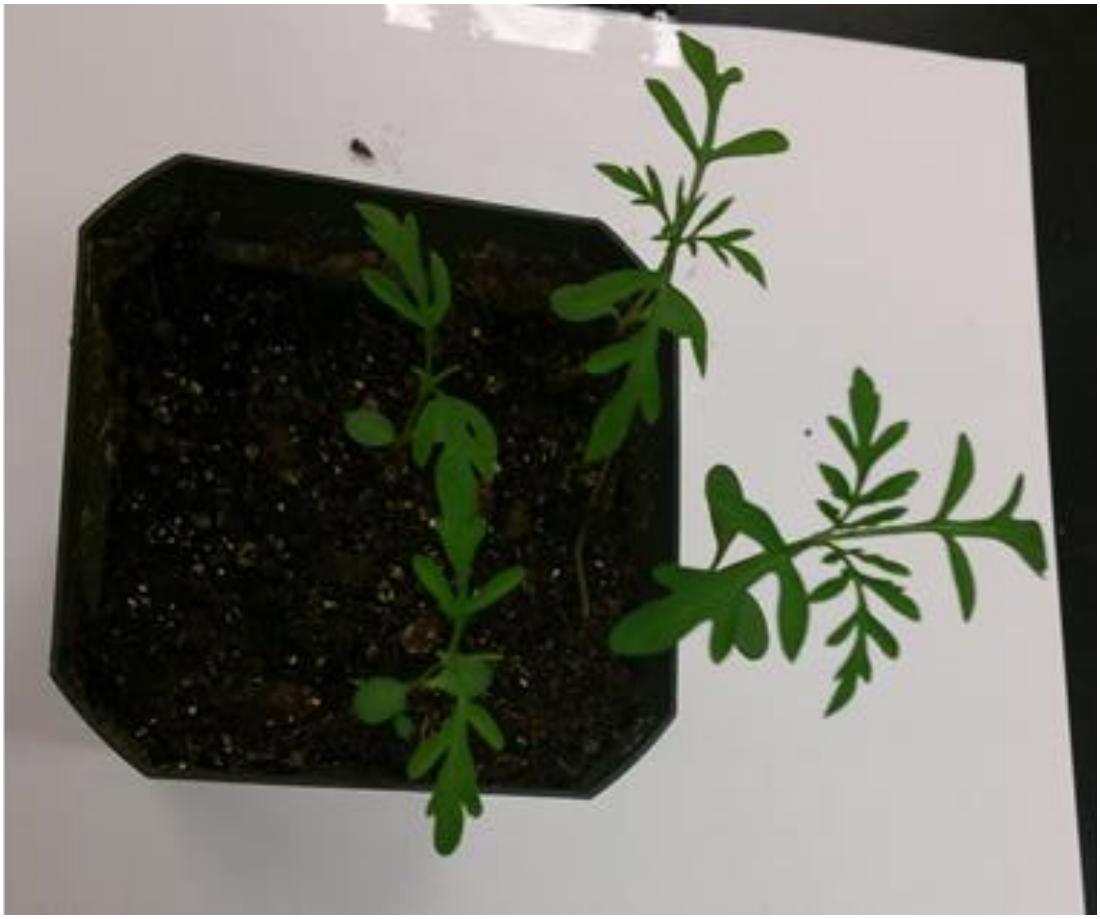

This weed is _____

CROP PRODUCTS and CROP QUALITY

10.

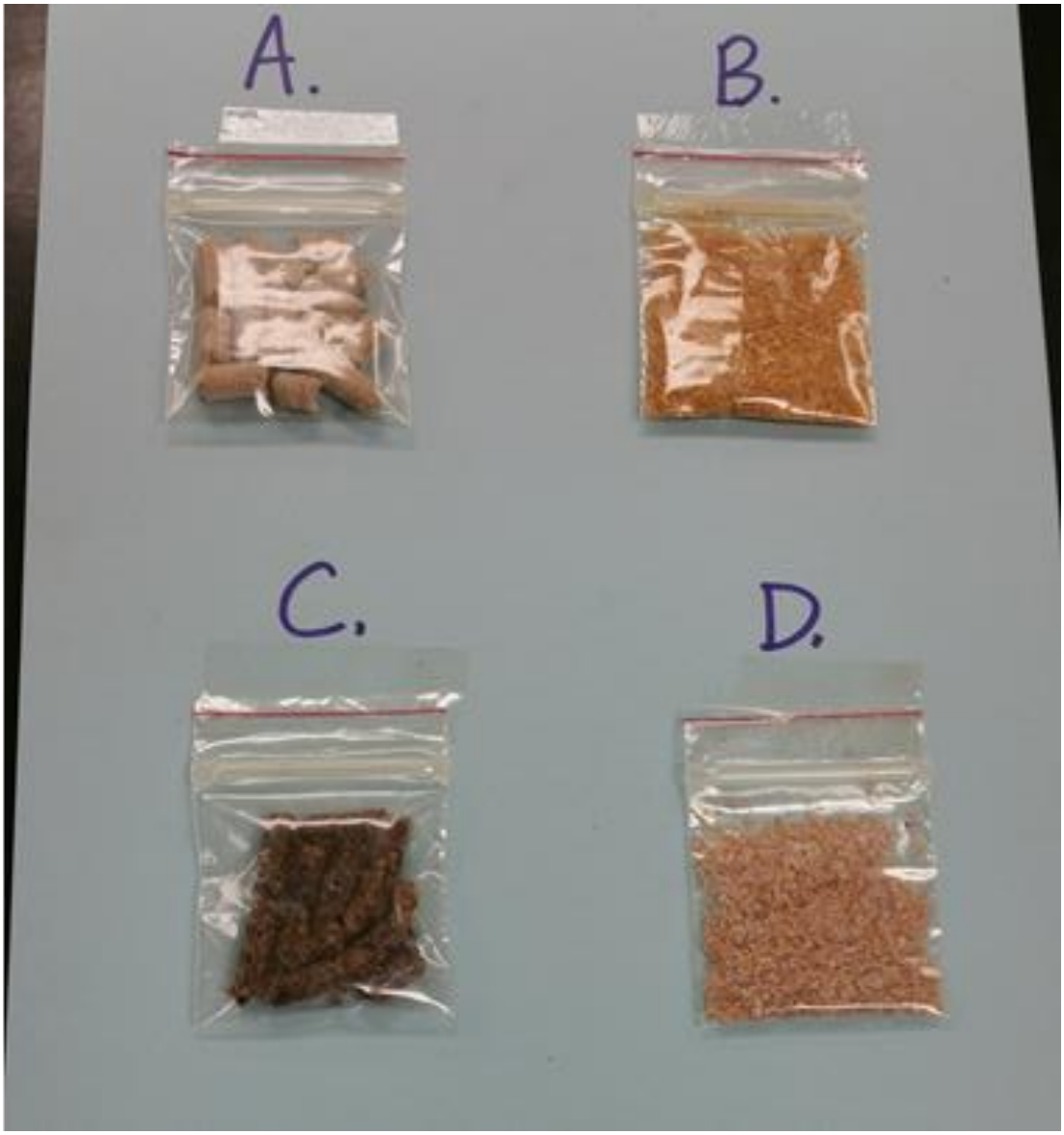

TWO PARTS ANSWER: A, B, C, or D for each.

a. Which feed ingredient is made from cotton?

b. Which feed ingredient is make from corn?

List both answers in correct order.

CROP DISEASE

11.

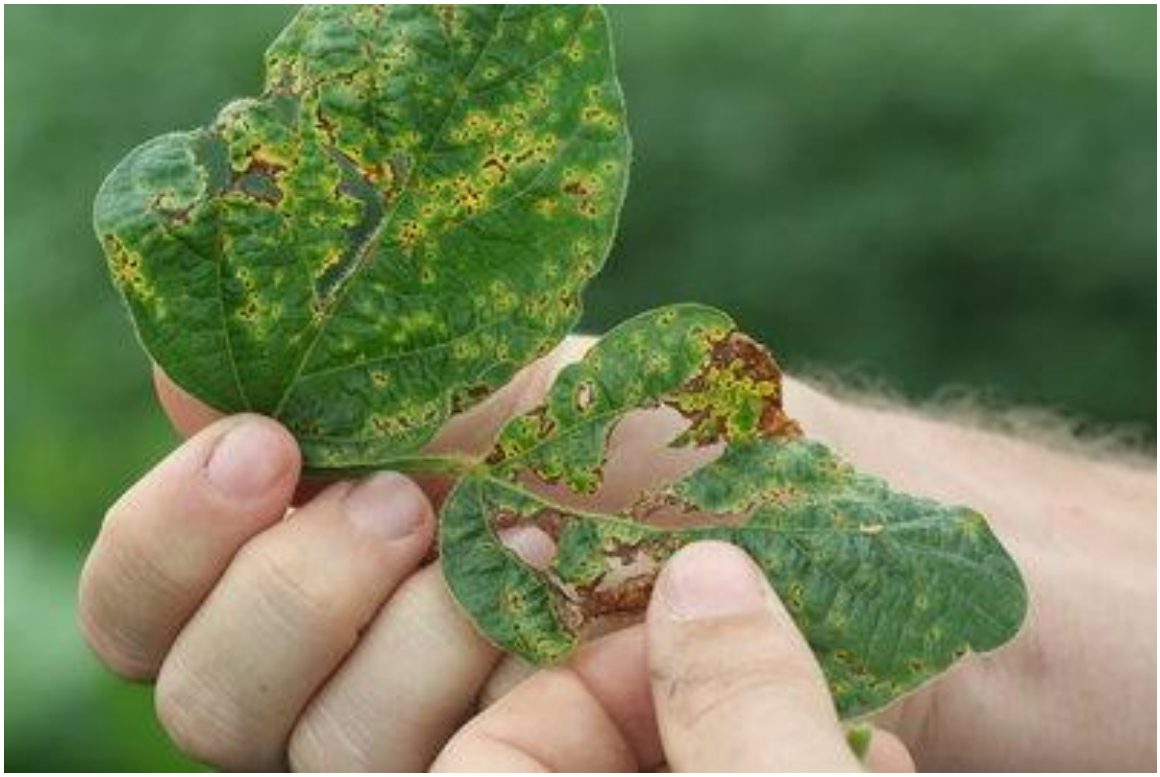

This soybean disease is:

A) pod and stem rot of soybean
B) bacterial blight of soybean
C) bean pod mottle virus
D) soybean rust
E) Phytophthora root rot
F) purple stain of soybean

PLANT STRUCTURE - SPECIALIZED STEMS

12.

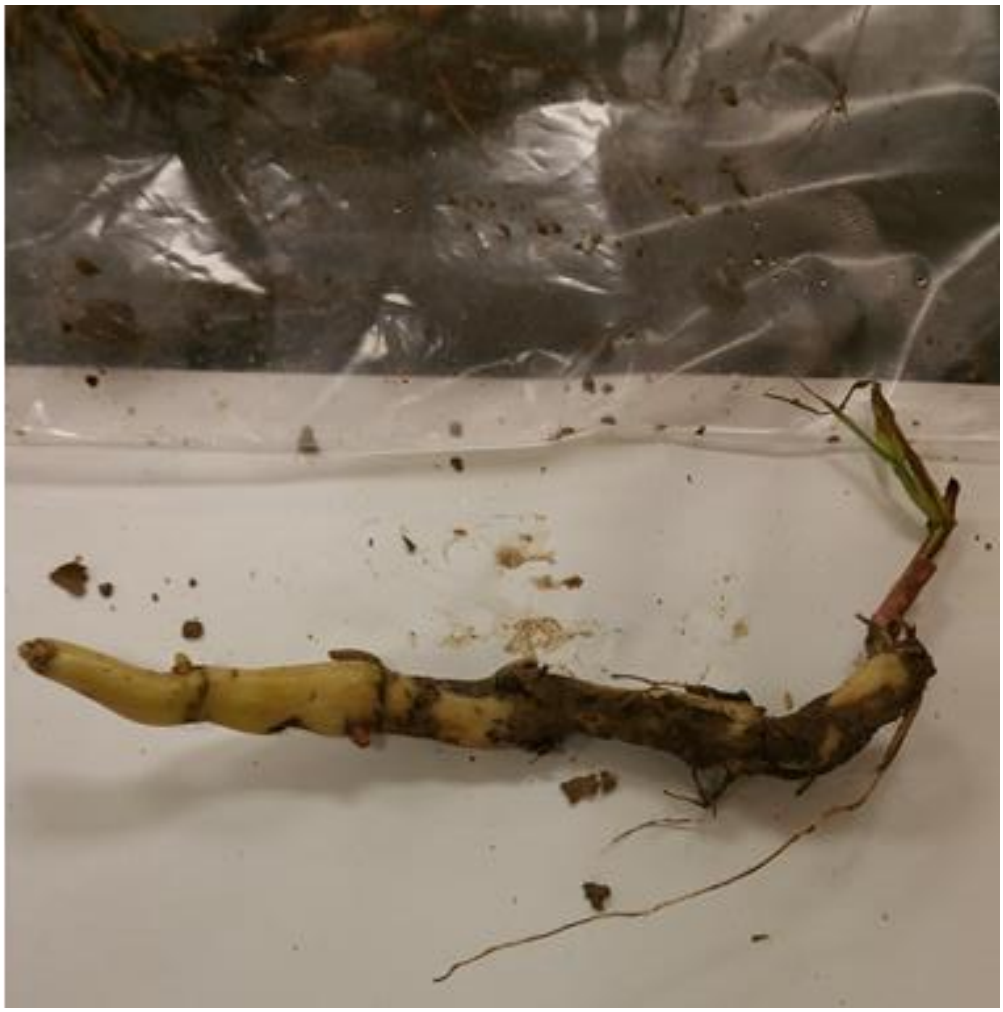

The type of specialized underground stem shown here that is used for asexual propagation of this weed is called a:

A) Rhizome
B) Bulb
C) Tuber
D) Stolon
E) Crown

CROP INSECT

13.

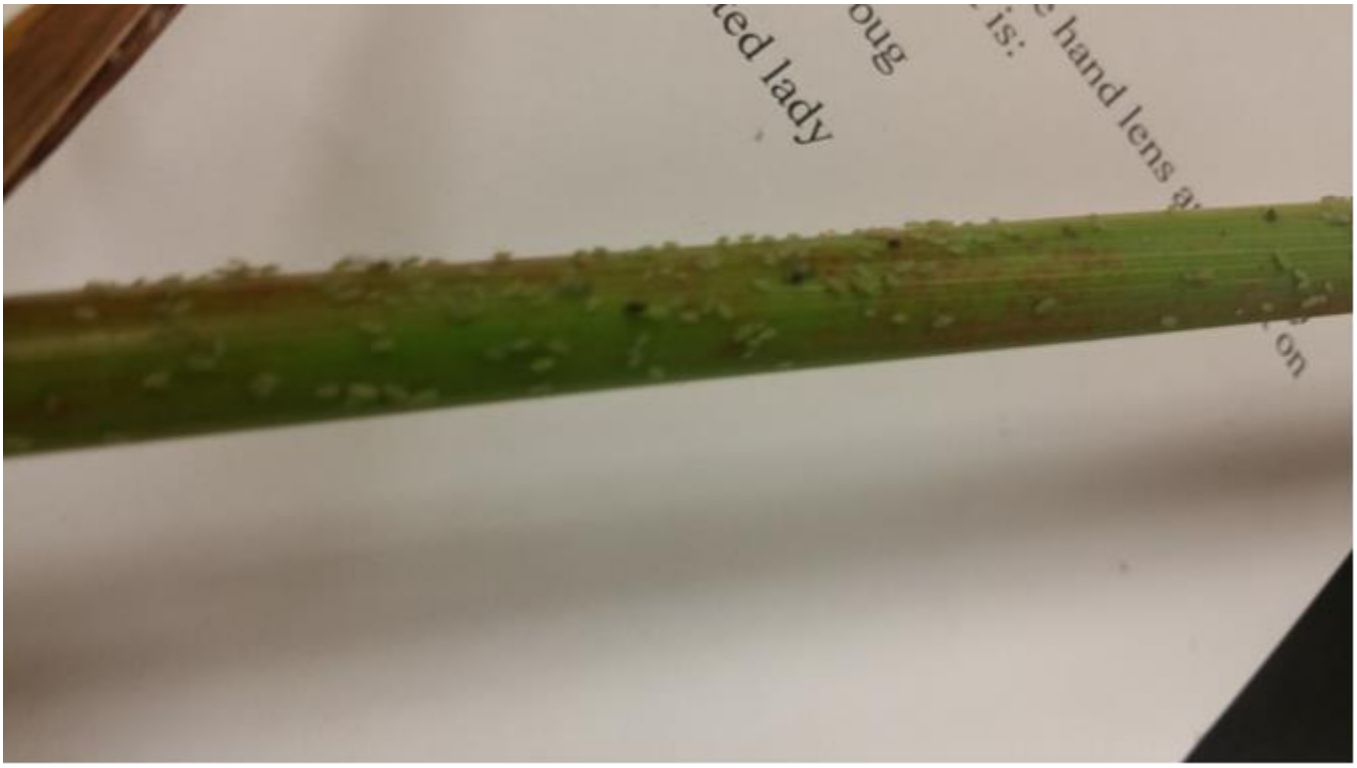

Identify the insects on the sorghum plant on display. Use the hand lens and look on the stem and leaf sheaths of the tallest shoot. This insect is:

A) blister beetle
B) lacewing
C) stinkbug
D) chinch bug
E) aphid
F) painted lady

CROP MANAGEMENT PROBLEM

14.

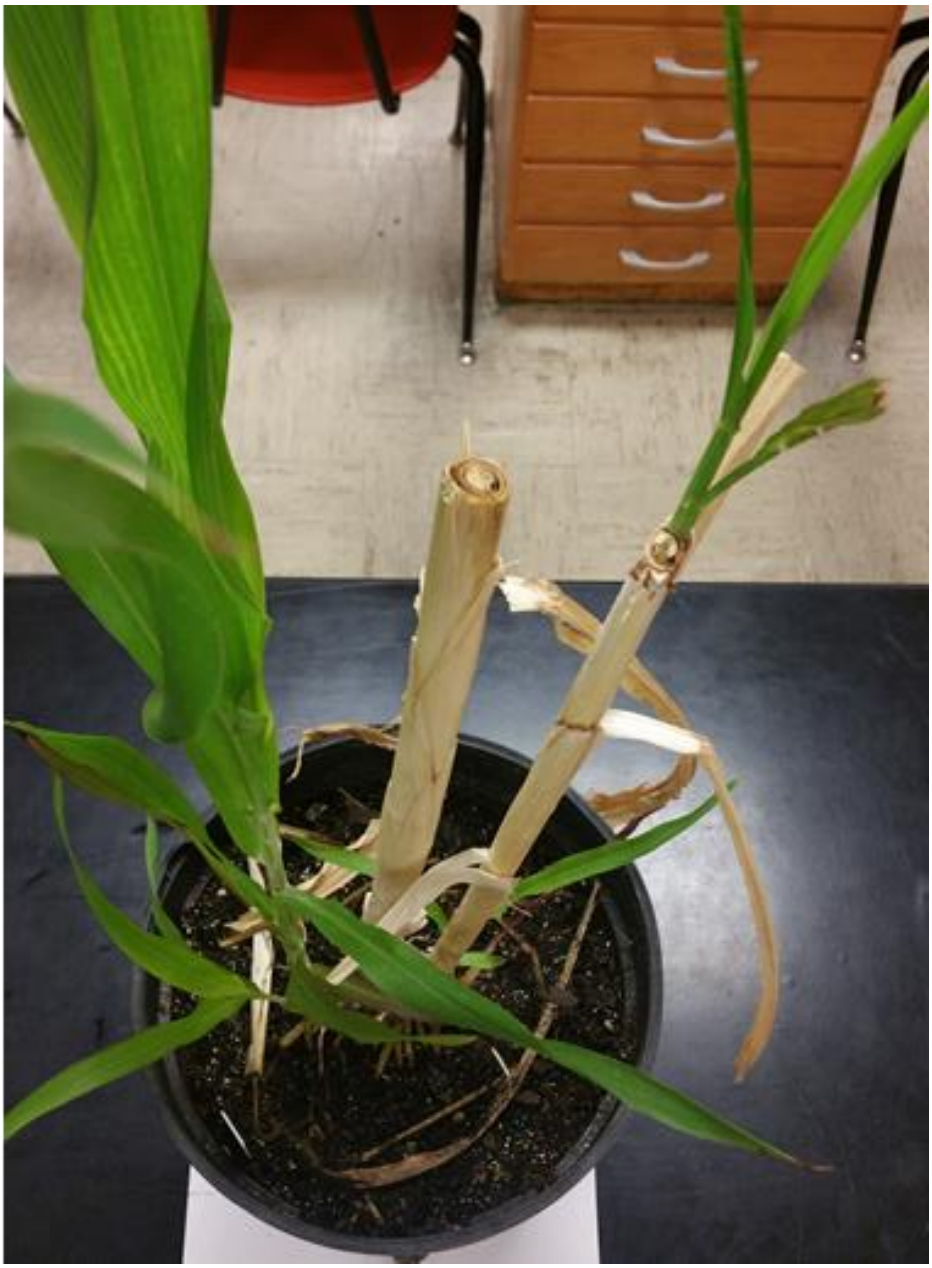

Assume this plant is from a grain sorghum field that has been harvested 1 month ago when it was dry. Because of favorable growing conditions lately, it has started to regrow from the crown and stem. The farmer would like to graze his cows on the stalks and regrowth. Which of the following would be a potential concern?

A) aflatoxin from the old cut stems
B) prussic acid poisoning from the new regrowth leaves
C) nitrate poisoning from the new regrowth leaves
D) vomitoxin from the seed that may have been dropped on the ground
E) none of the above are concerns related to sorghum

FORAGE CROP MANAGMENT

15.

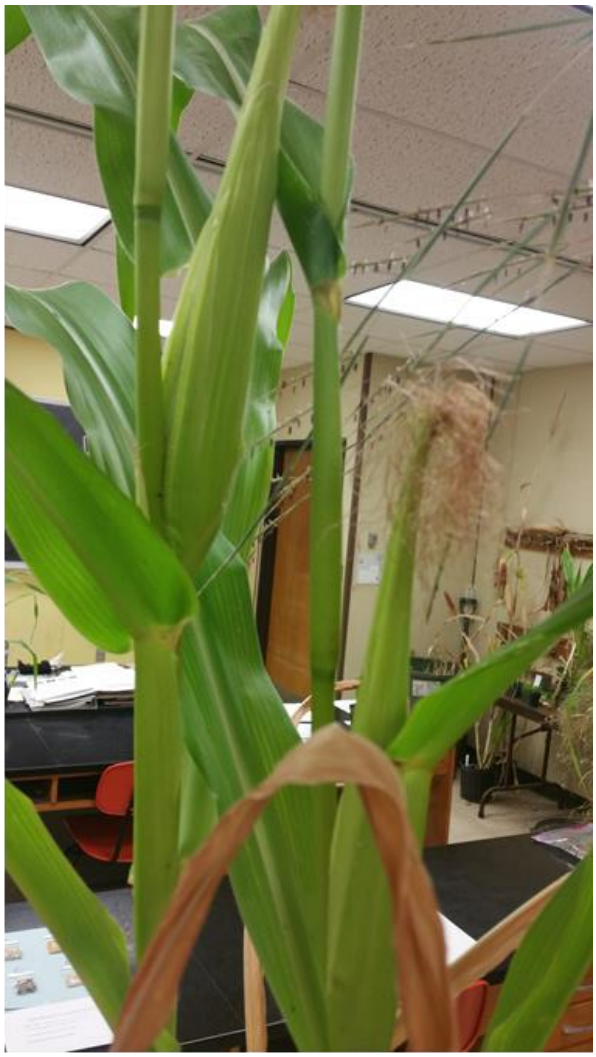

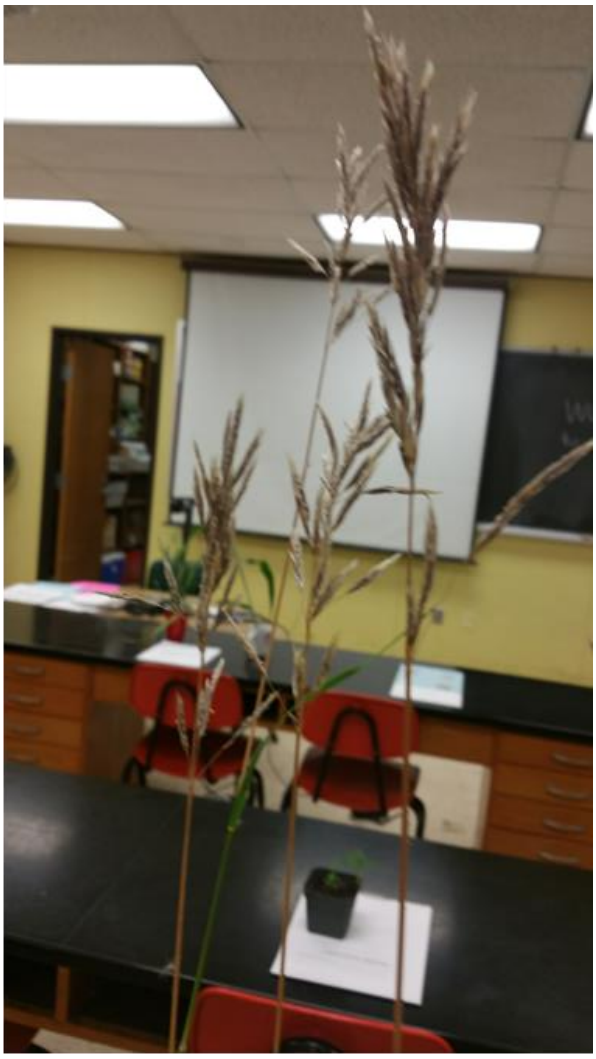

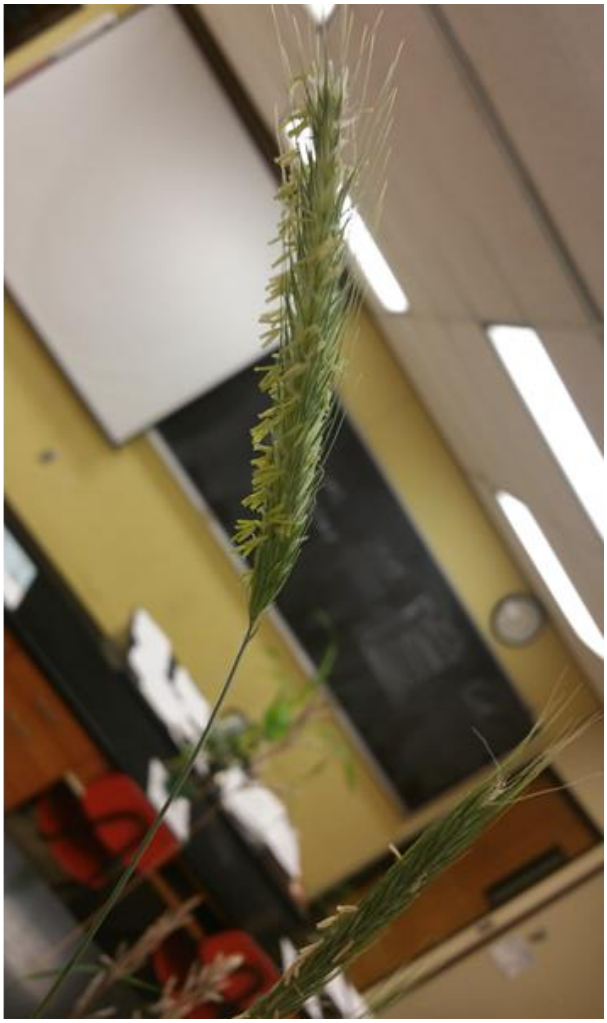

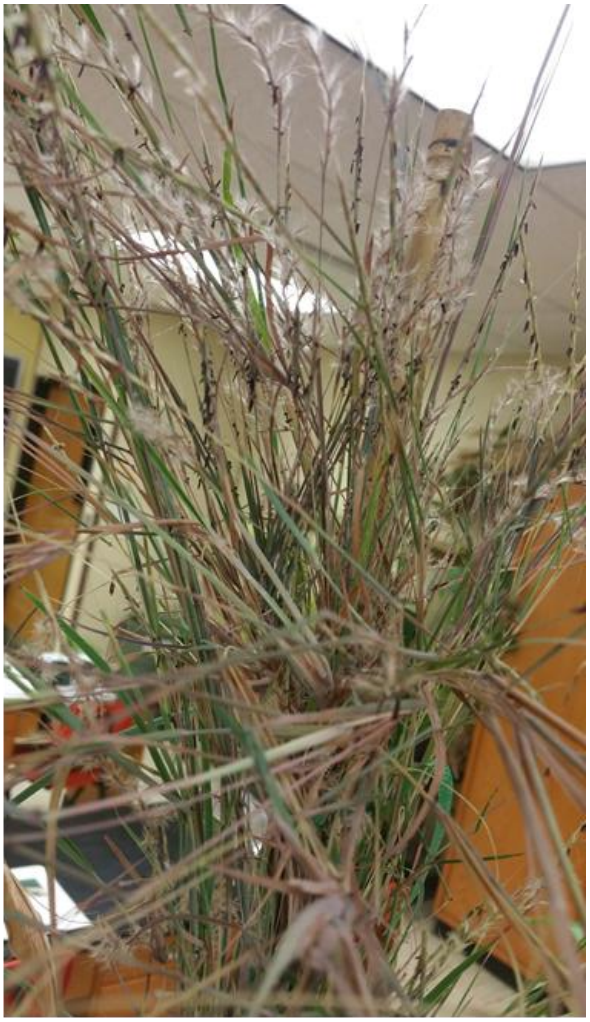

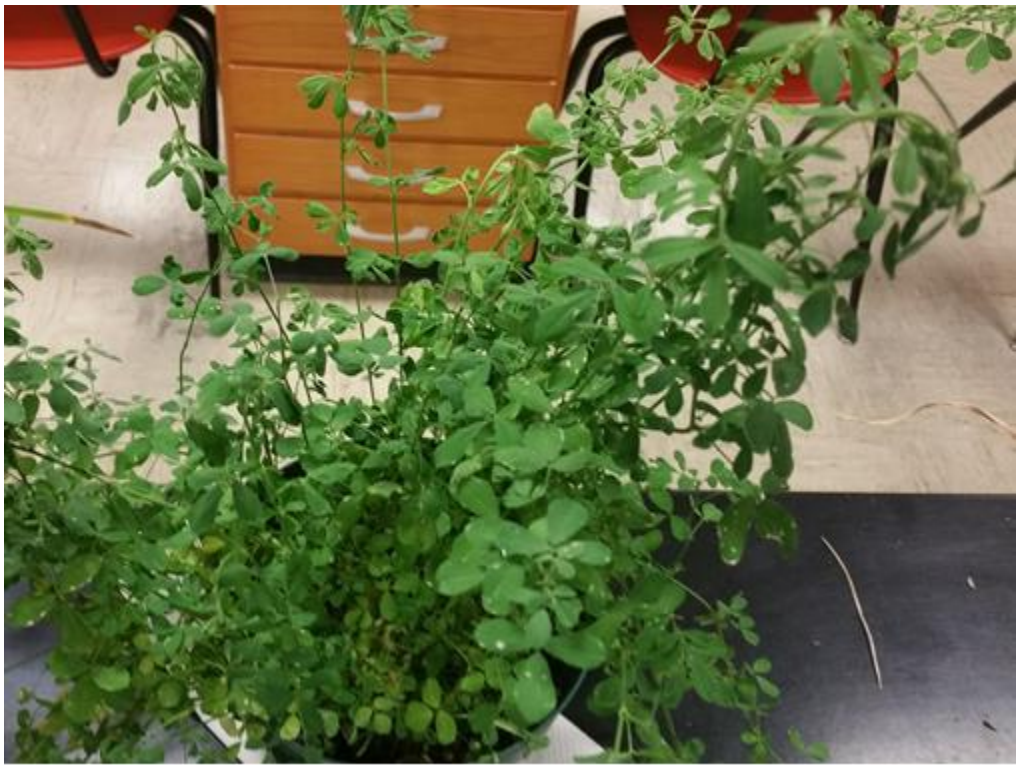

TWO PARTS. Shown are five plants commonly used as forages in Kansas.

ANSWER with the name of the forage crop that fits these descriptions.

a. Which one is classified as a perennial, warm-season, native forage grass?

b. Which one is classified as a winter annual, cool-season, introduced, temporary forage crop?

List both answers in correct order.

SEED BAG LABELS

16.

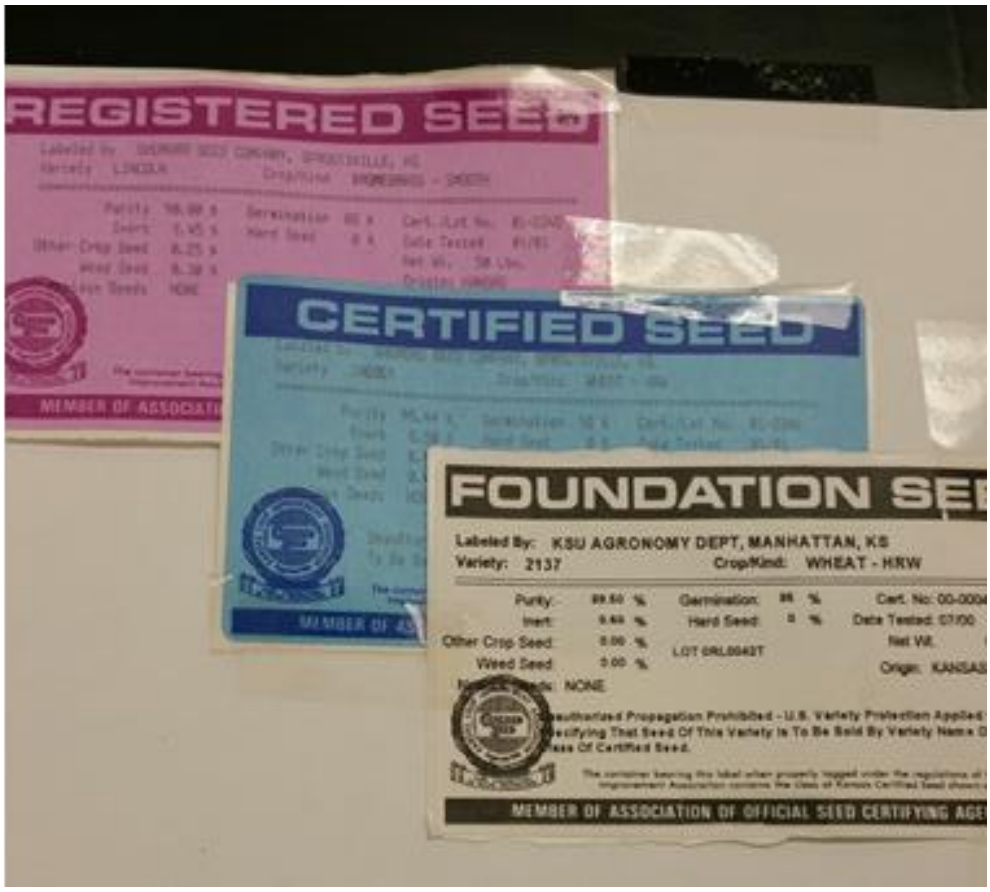

Shown are three standard tags that may be found on pedigreed seed regulated by state crop improvement associations. The correct order of generation of production for these three seed classes is:

A. Certified → Registered → Foundation
B. Foundation → Certified → Registered
C. Registered → Certified → Foundation
D. Certified → Foundation → Registered
E. Foundation → Registered → Certified
F. Registered → Foundation → Certified

VEGETATIVE WEED ID

17.

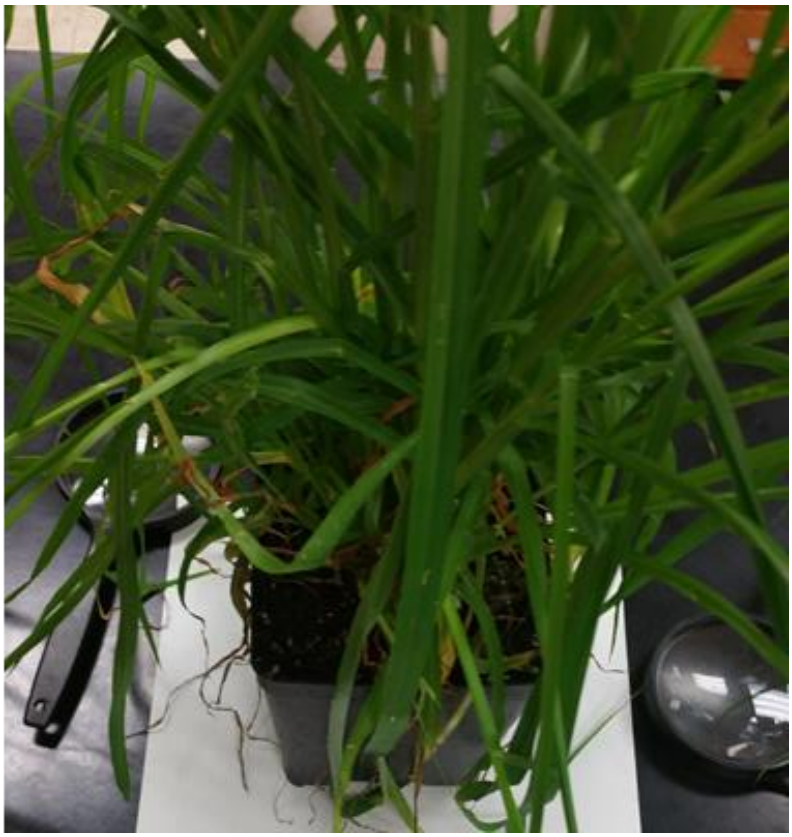

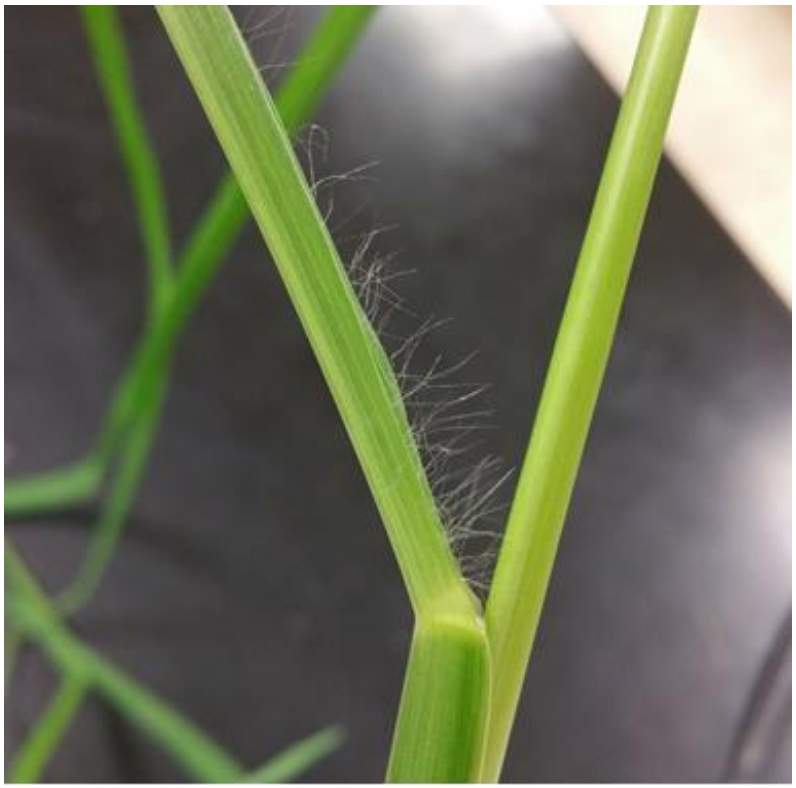

This weed is _____

SEED BAG LABELS

18.

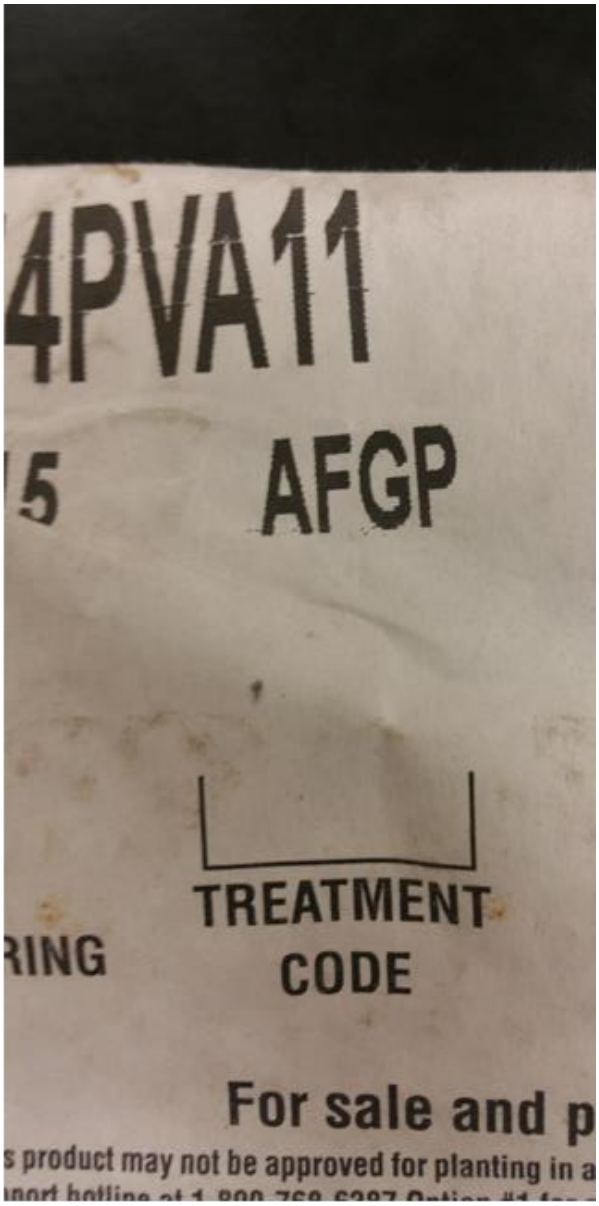

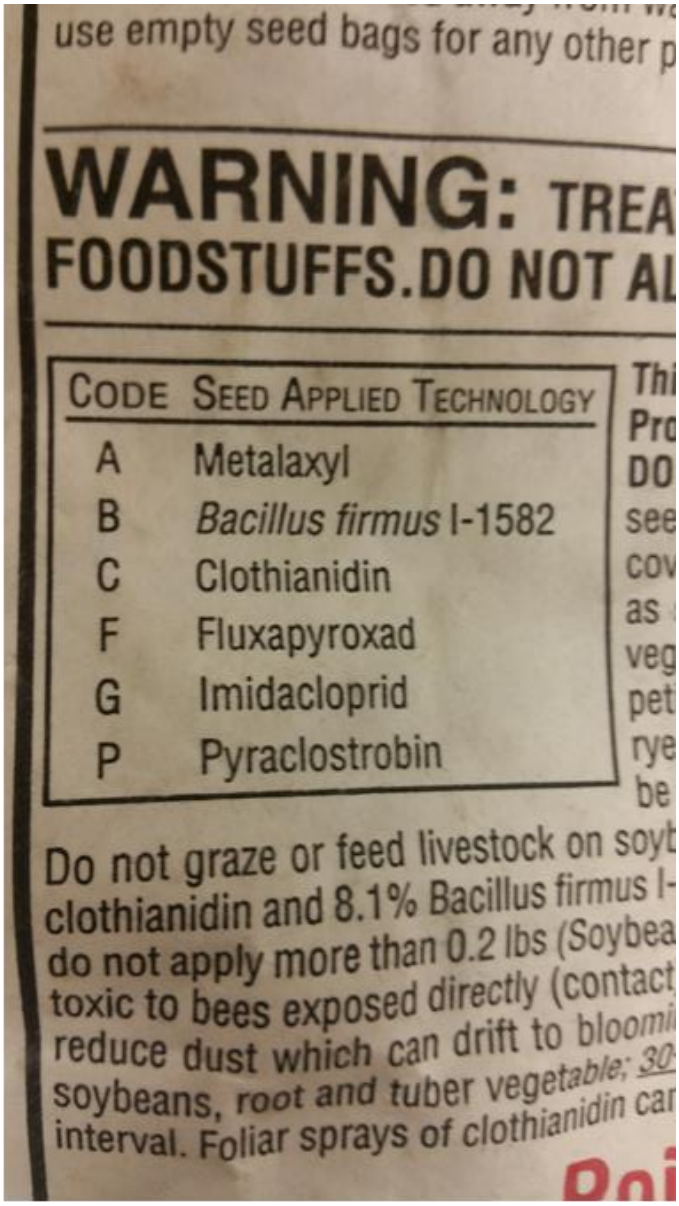

Use the Asgrow seed bag provided. How many <u>different</u> chemicals are in the seed treatment?

HERBICIDE LABEL

19.

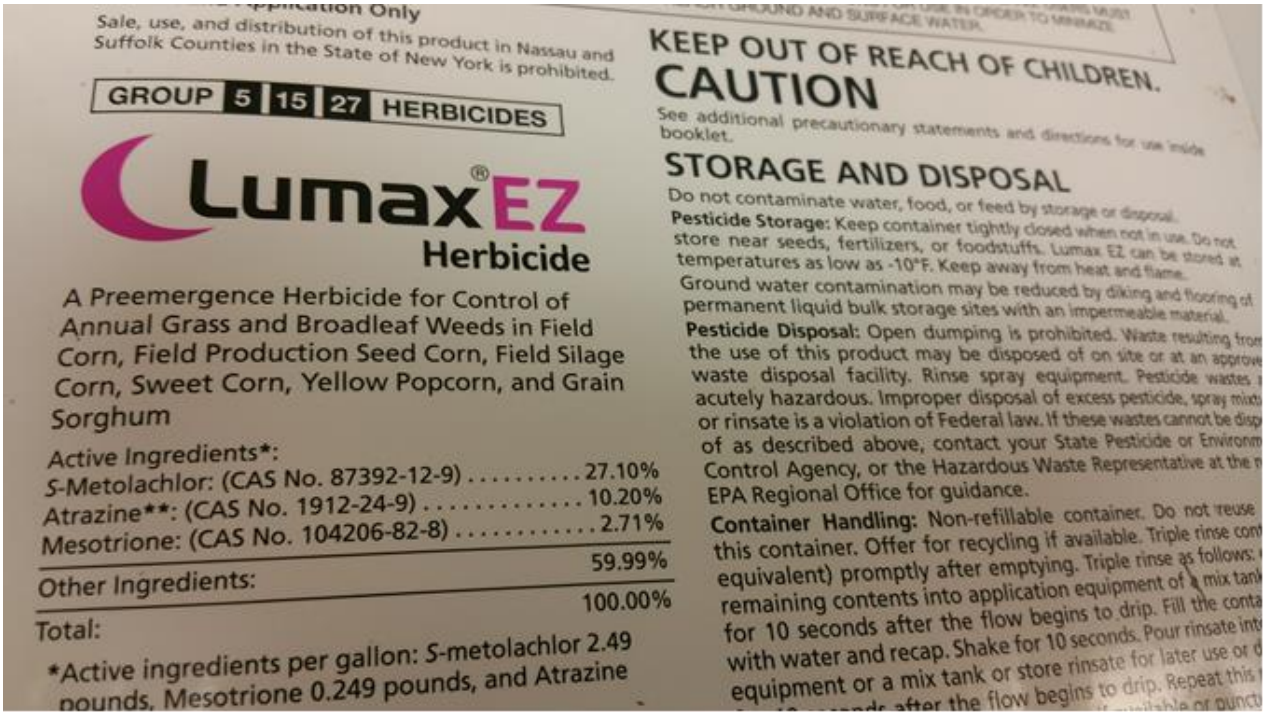

TWO PARTS Use the Lumax EZ containers to answer the following questions.

a. What is the signal word for this herbicide?

b. How many different sites of action are represented in the active ingredients.

List both answers in correct order.

Sale, use, and distribution of this product in Nassau and Suffolk Counties in the State of New York is prohibited.

GROUP 5 15 27 HERBICIDES

Lumax® EZ Herbicide

A Preemergence Herbicide for Control of Annual Grass and Broadleaf Weeds in Field Corn, Field Production Seed Corn, Field Silage Corn, Sweet Corn, Yellow Popcorn, and Grain Sorghum

Active Ingredients*:
S-Metolachlor: (CAS No. 87392-12-9) 27.10%
Atrazine**: (CAS No. 1912-24-9) 10.20%
Mesotrione: (CAS No. 104206-82-8) 2.71%
Other Ingredients: 59.99%
Total: 100.00%

*Active ingredients per gallon: S-metolachlor 2.49 pounds, Mesotrione 0.249 pounds, and Atrazine

KEEP OUT OF REACH OF CHILDREN.

CAUTION

See additional precautionary statements and directions for use inside booklet.

STORAGE AND DISPOSAL

Do not contaminate water, food, or feed by storage or disposal.

Pesticide Storage: Keep container tightly closed when not in use. Do not store near seeds, fertilizers, or foodstuffs. Lumax EZ can be stored at temperatures as low as -10°F. Keep away from heat and flame.

Ground water contamination may be reduced by diking and flooring of permanent liquid bulk storage sites with an impermeable material.

Pesticide Disposal: Open dumping is prohibited. Waste resulting from the use of this product may be disposed of on site or at an approve waste disposal facility. Rinse spray equipment. Pesticide wastes acutely hazardous. Improper disposal of excess pesticide, spray mixt or rinsate is a violation of Federal law. If these wastes cannot be disp of as described above, contact your State Pesticide or Environm Control Agency, or the Hazardous Waste Representative at the EPA Regional Office for guidance.

Container Handling: Non-refillable container. Do not reuse this container. Offer for recycling if available. Triple rinse cont equivalent) promptly after emptying. Triple rinse as follows: remaining contents into application equipment of a mix tank for 10 seconds after the flow begins to drip. Fill the conta with water and recap. Shake for 10 seconds. Pour rinsate into equipment or a mix tank or store rinsate for later use or d

PESTICIDE APPLICATION

20.

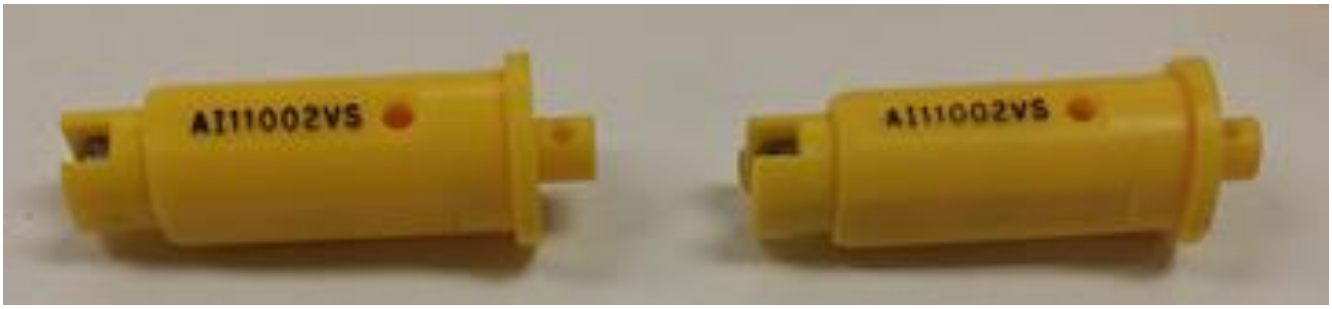

TWO PARTS. Use the nozzle tips on display to answer the following two statements.

a. At standard 40 PSI pressure, the nozzle delivery rate of these nozzle tips should be _____ gallons per minute (GPM)

b. The angle of the spray pattern will be _____ degrees.

List both answers in correct order.

SOIL TEXTURE

21.

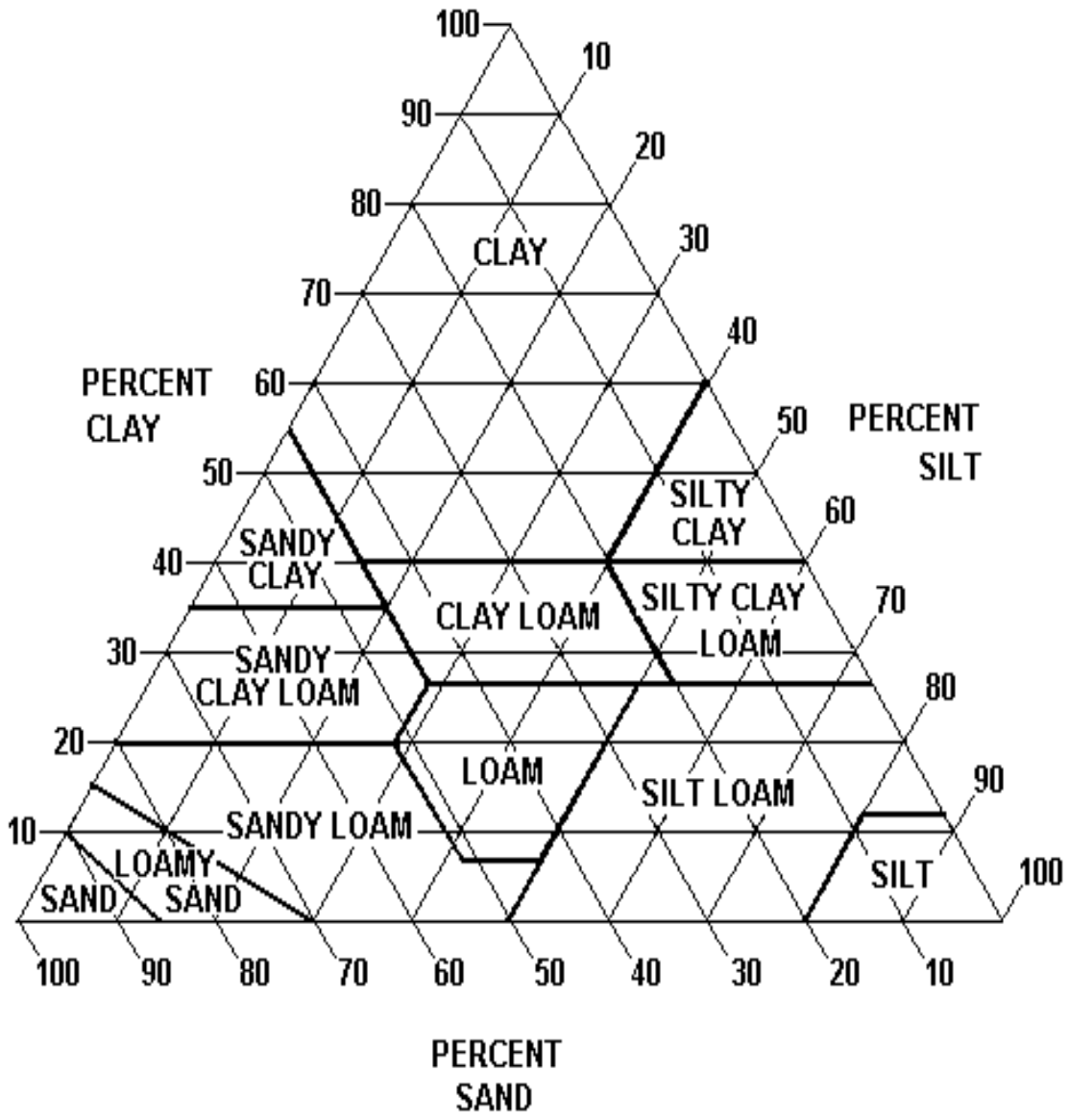

The correct soil textural class for a soil with 10 % clay, 60 % silt, and 30 % sand is a _____.

PLANT STRUCTURE – DICOT LEAVES

22.

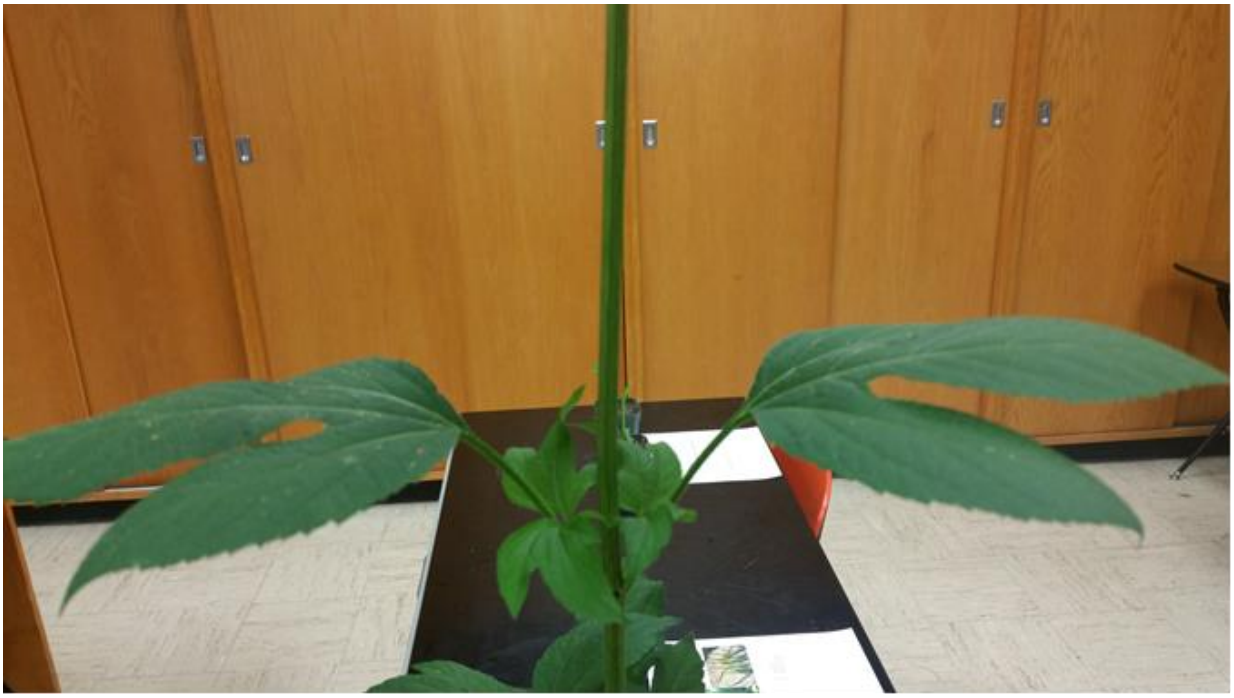

The proper description of the leaf type and leaf arrangement for this plant is:
    A) Simple leaf, alternate arrangement
    B) Simple leaf, opposite arrangement
    C) Palmately compound leaf, alternate arrangement
    D) Palmately compound leaf, opposite arrangement
    E) Pinnately compound leaf, alternate arrangement
    F) Pinnately compound leaf, opposite arrangement

CROP DISEASE

23.

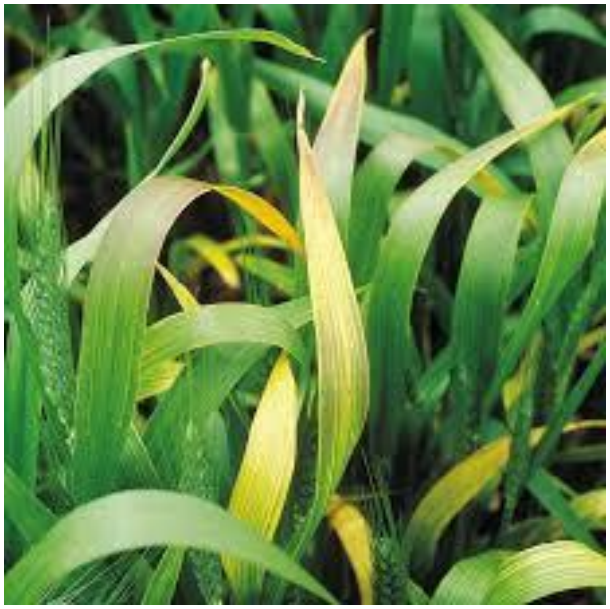

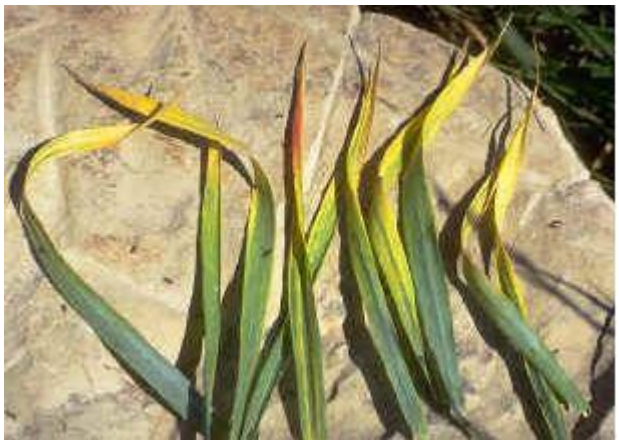

This disease is:

A) loose smut of wheat
B) barley yellow dwarf virus
C) wheat streak mosaic virus
D) wheat scab
E) stem rust of wheat
F) leaf rust of wheat

CROP GROWTH AND DEVELOPMENT

24.

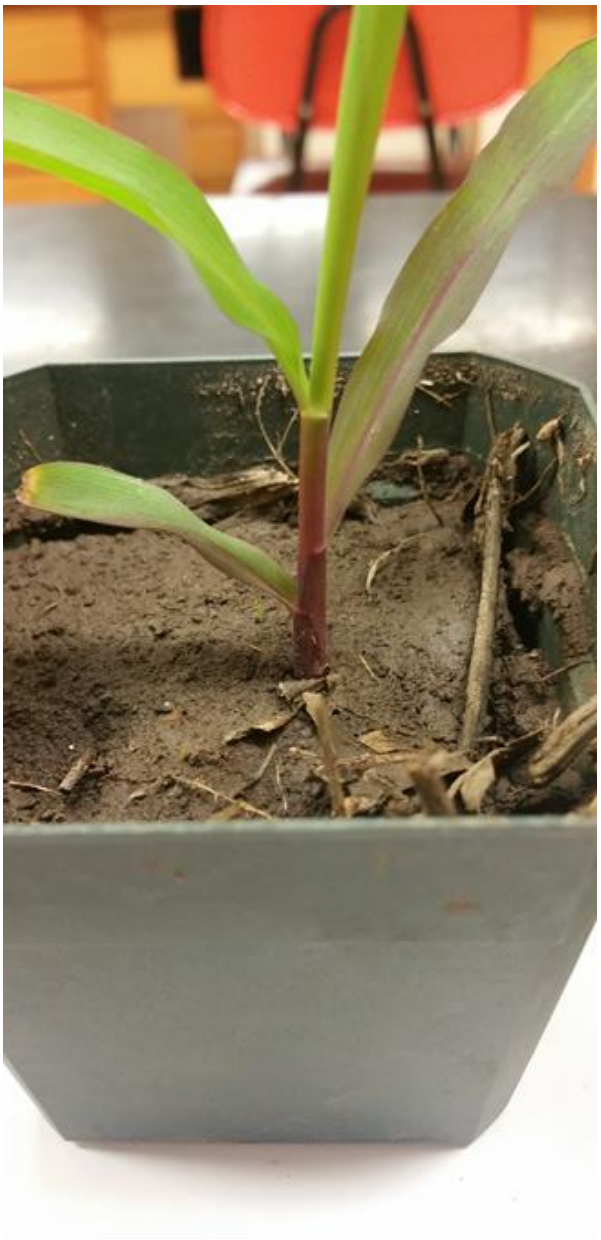

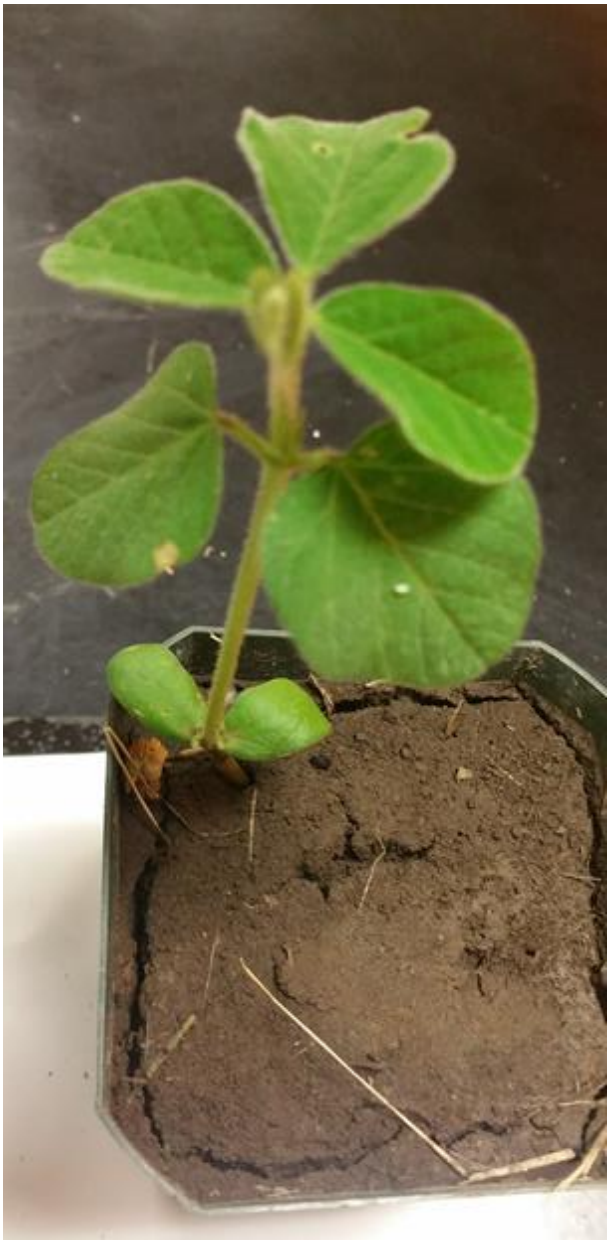

TWO PARTS. Give the correct **<u>vegetative developmental stage</u>** for the plants shown.

a. The vegetative stage is of the corn plant is _____ (letter and number).

b. The vegetative stage is of the soybean plant is _____ (letter and number).

List both answers in correct order.

CHEMICAL WEED CONTROL

25.

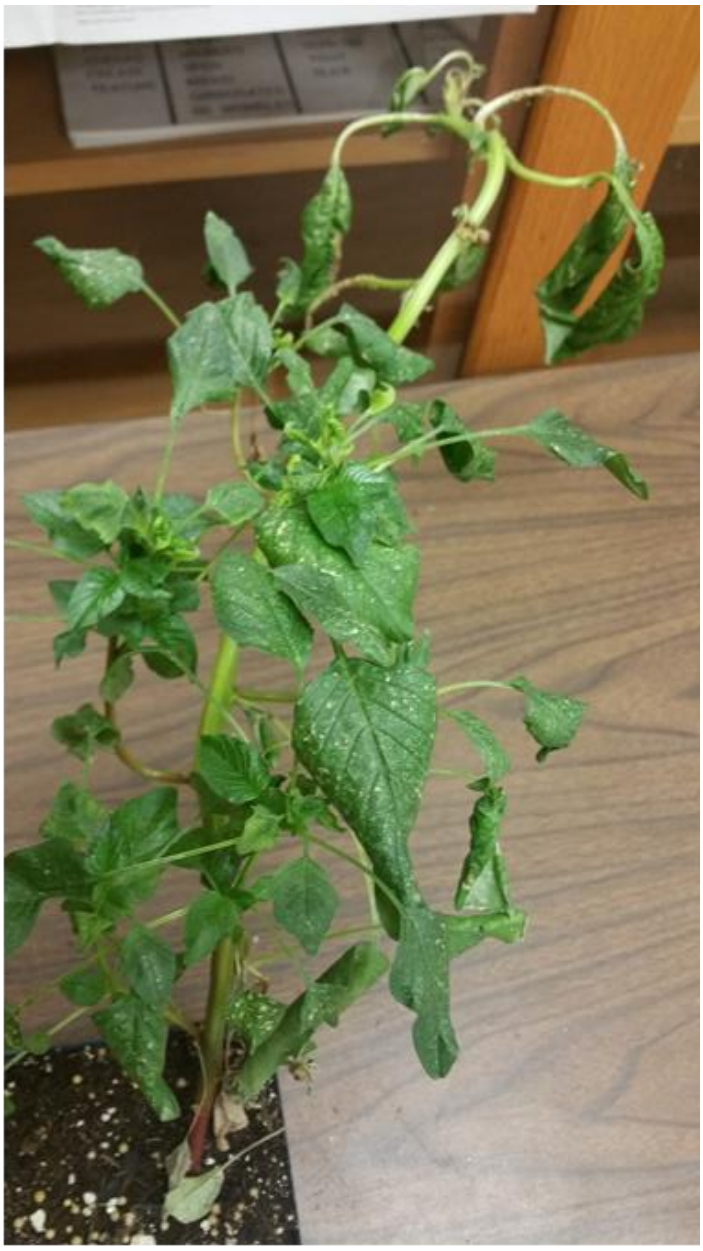

A herbicide was applied POST-EMERGENCE to this plant several weeks ago. Based on the symptoms, the most likely site of action and herbicide used was:

A) EPSP Synthase Inhibitor (glyphosate)
B) T1R1 Auxin Receptor/Growth Regulator (dicamba)
C) Photosystem II Inhibitor (atrazine)
D) HPPD Inhibitor (mesotrione)
E) PPO Inhibitor (acifluorfen)

You may refer to the herbicide group number classification chart on the glass door.

CROP INSECT

26.

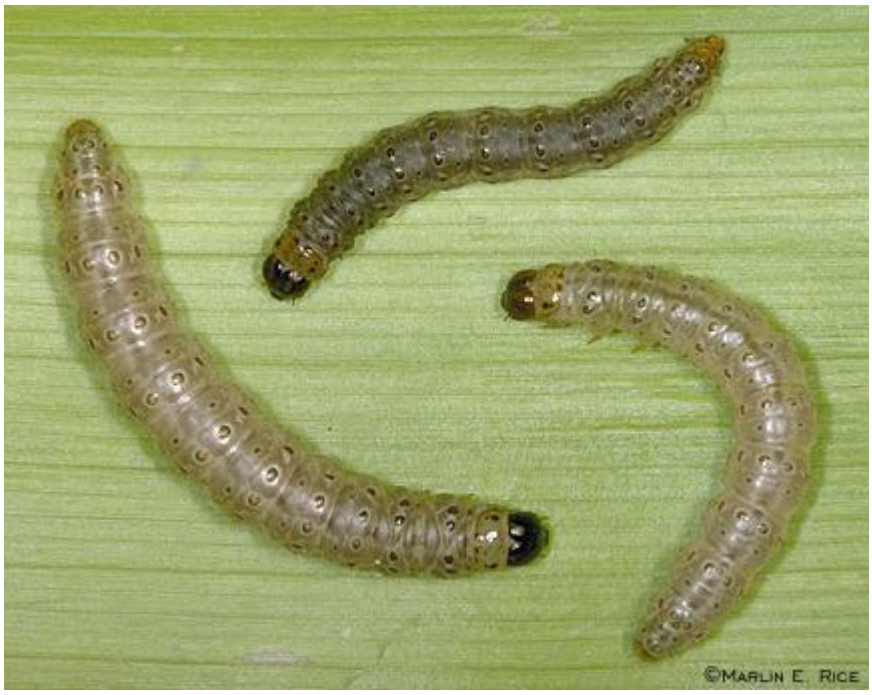

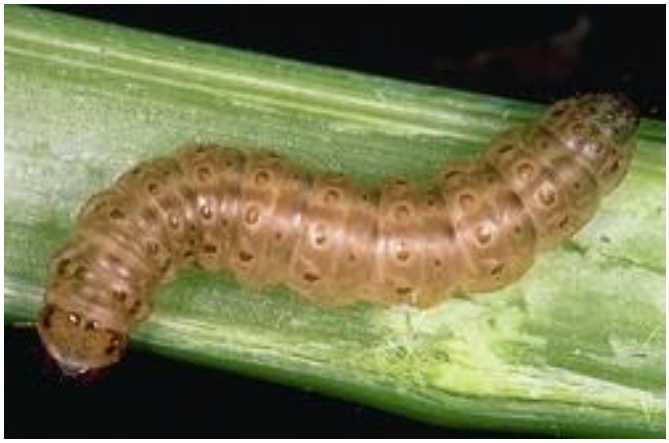

This insect is

A)	corn earworm	D)	fall armyworm
B)	green cloverworm	E)	European corn borer
C)	corn rootworm	F)	black cutworm

CROP DISEASE

27.

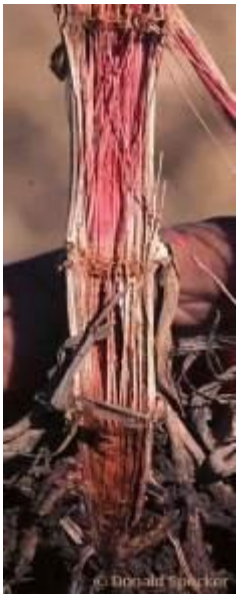

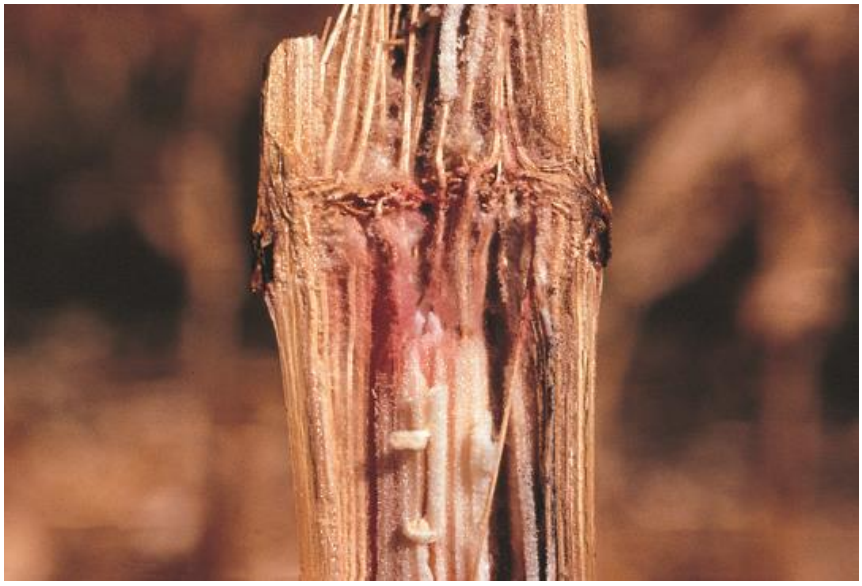

This disease is:

A) charcoal rot
B) pod and stem rot
C) Gibberella stalk rot
D) stem rust
E) corn smut
F) blue eye mold

WEED MANAGEMENT

____28.

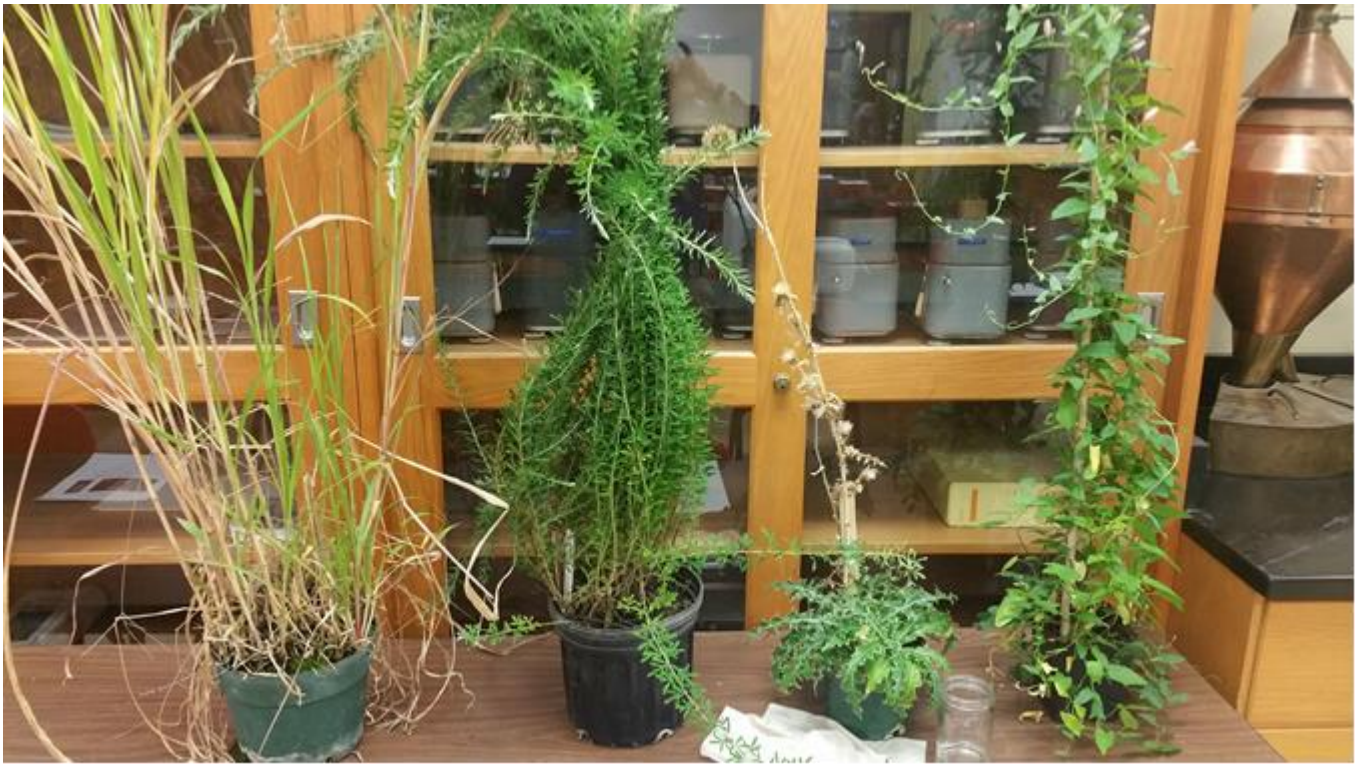

What is common about the four weeds on display here?

A) they are all perennials
B) they are all dicots
C) they are all noxious in Kansas
D) they are all resistant to essentially every common herbicide group
E) all of the above

CROP BOTANY

29.

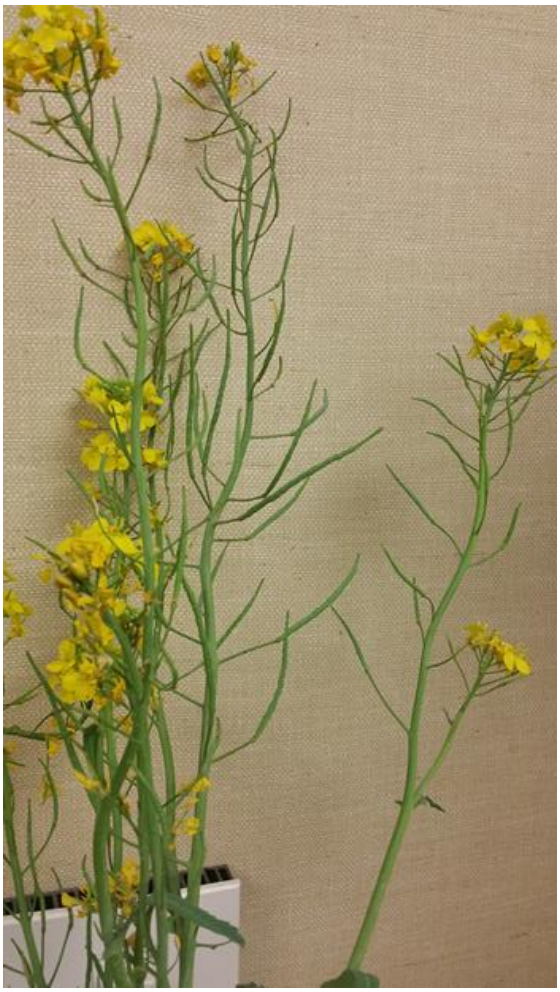

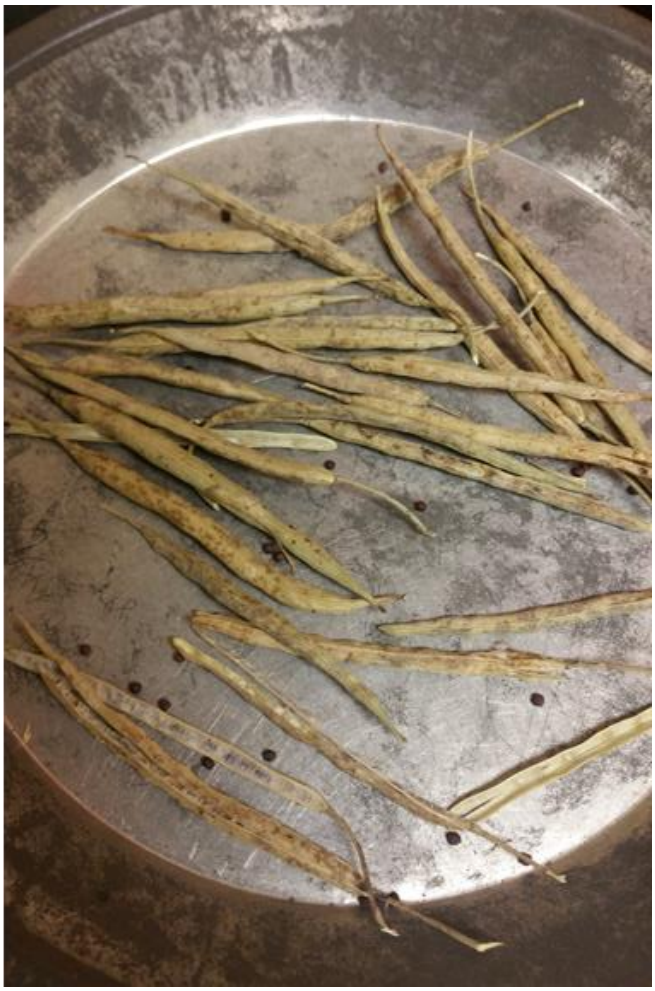

TWO PARTS. Canola is a relatively new crop in Kansas. Shown here are plants in three stages – rosette, flowering and mature (with fruit). Answer the following questions about the botany of canola:

a. The inflorescence type shown on the flowering or mature plant is called a (an):

A) spike
B) raceme
C) panicle
D) umbel
E) composite head

b. The dry fruit type shown on the mature plant or in the pan is called a (an):

A) capsule
B) achene
C) berry
D) silique
E) caryopsis

EQUIPMENT

30.

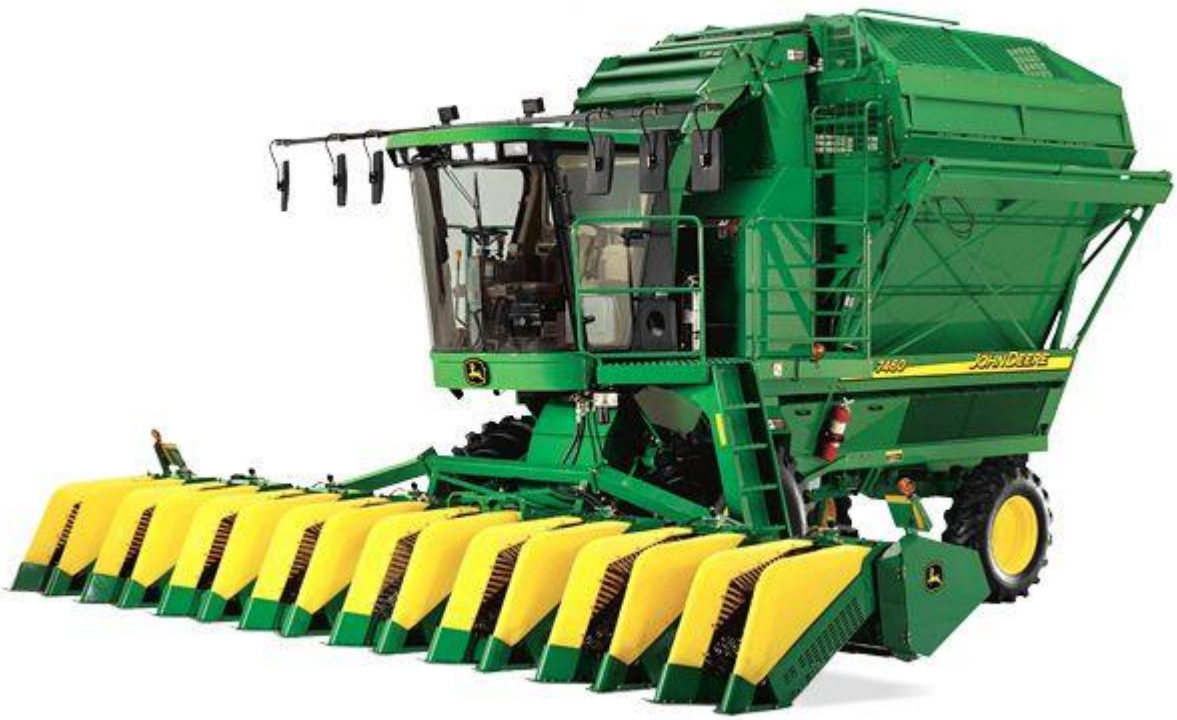

This piece of equipment is a (an) _____

BASIC CROP SCIENCE

____31.

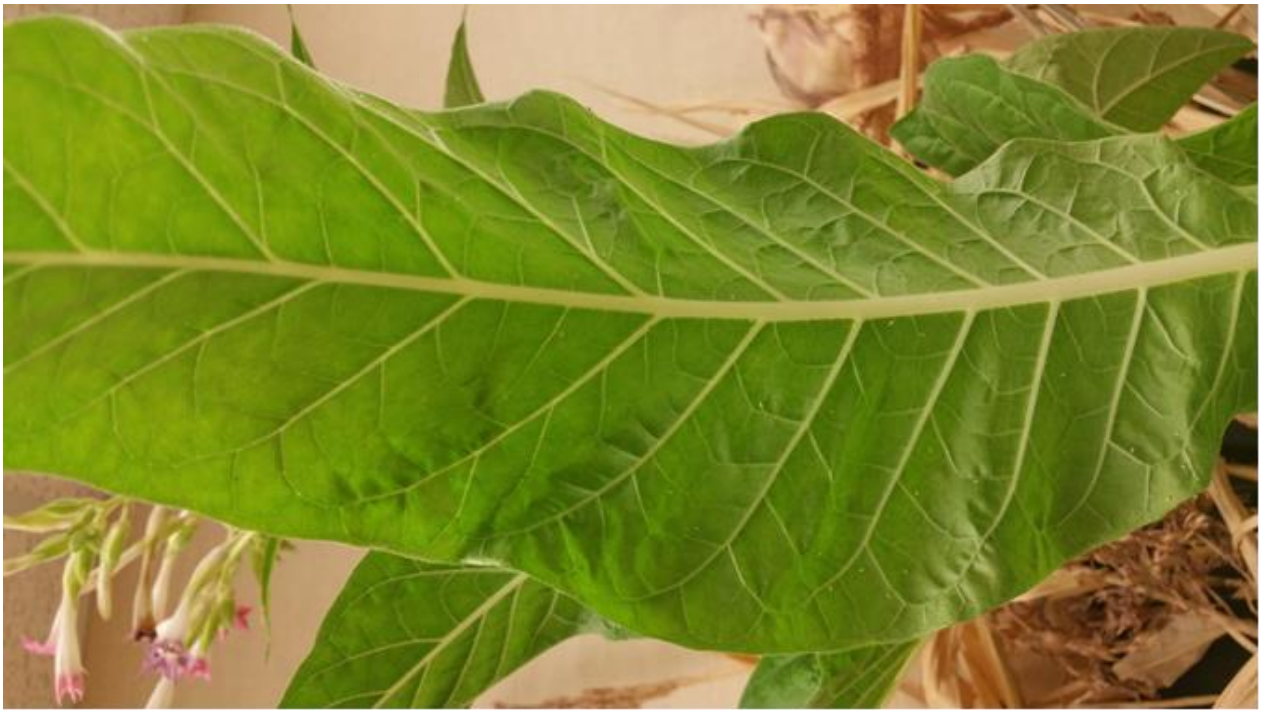

The venation pattern on the leaves of this tobacco plant is:

A) palmate
B) parallel
C) pinnate
D) alternate
E) opposite

CROP MANAGEMENT

32.

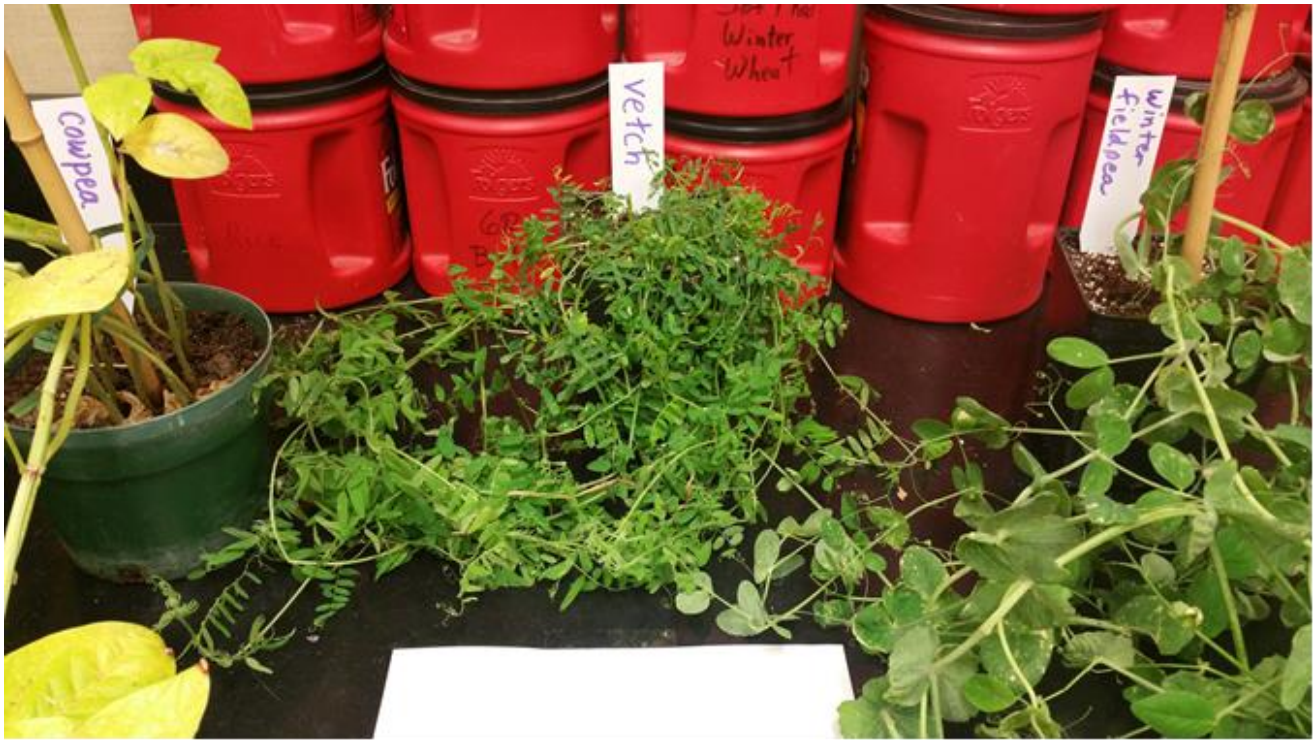

Shown here are three crop plants that have been increasing in popularity recently. What do they have in common?

A) The are all from the legume family
B) They all do symbiotic nitrogen fixation with the help of *Rhizobium* bacteria
C) They are all popular in cover crop seed mixes that are gaining popularity
D) They all have compound leaves
E) All of the above features are common to these three plants

PLANT STRUCTURE – CROP SEEDLINGS

33.

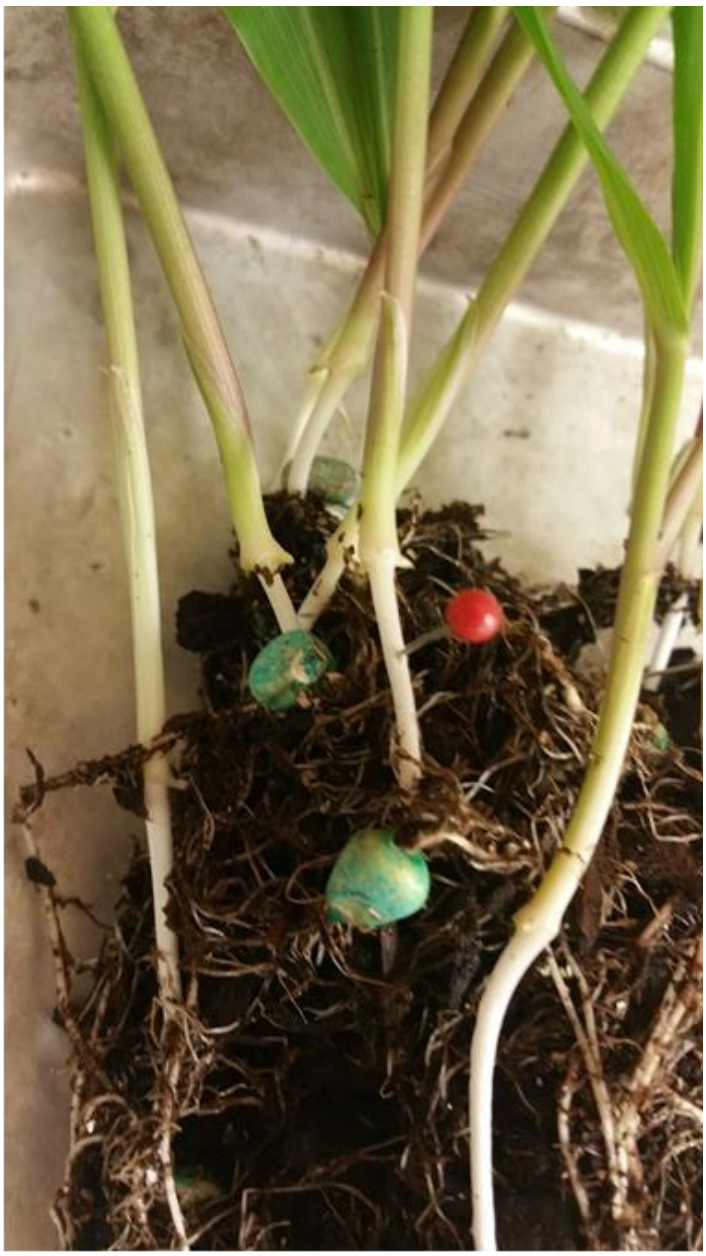

Name the part marked by the pins on these corn seedlings. It is the structure that adjusts for different planting depths so that the crown develops at about the same point just below the soil surface no matter how deep the seed is planted.

A) cotyledon
B) plumule
C) coleoptile
D) radicle
E) hypocotyl
F) mesocotyl

CROP GROWTH AND DEVELOPMENT

34.

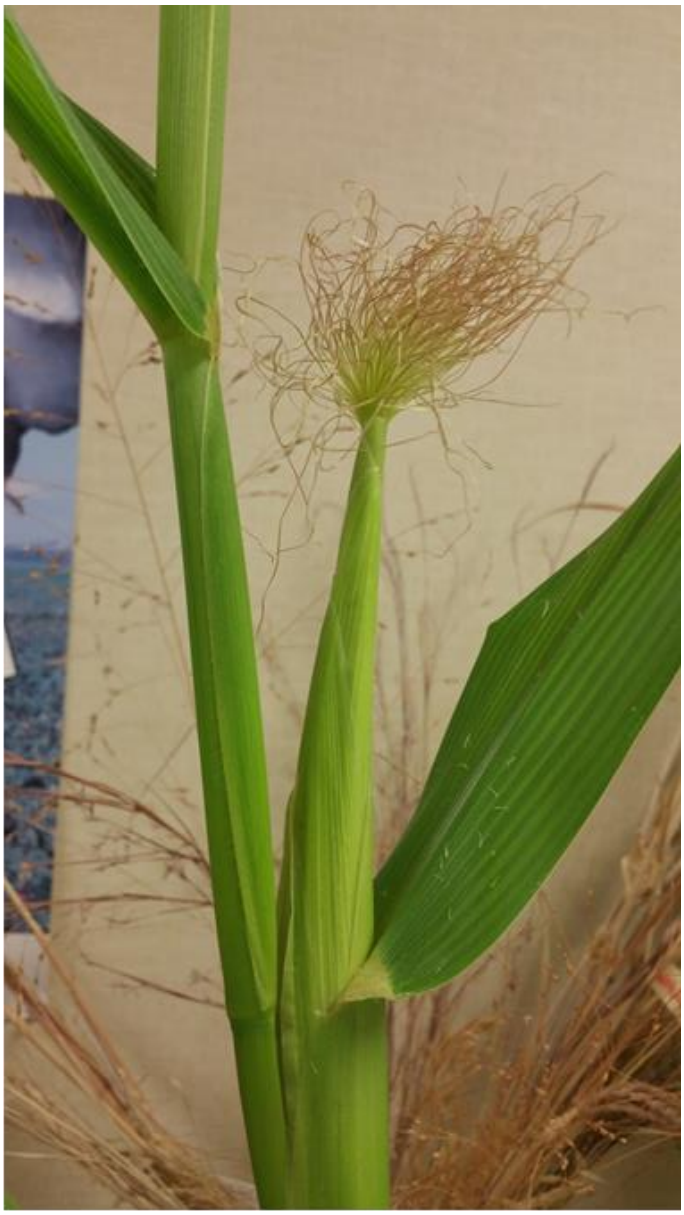

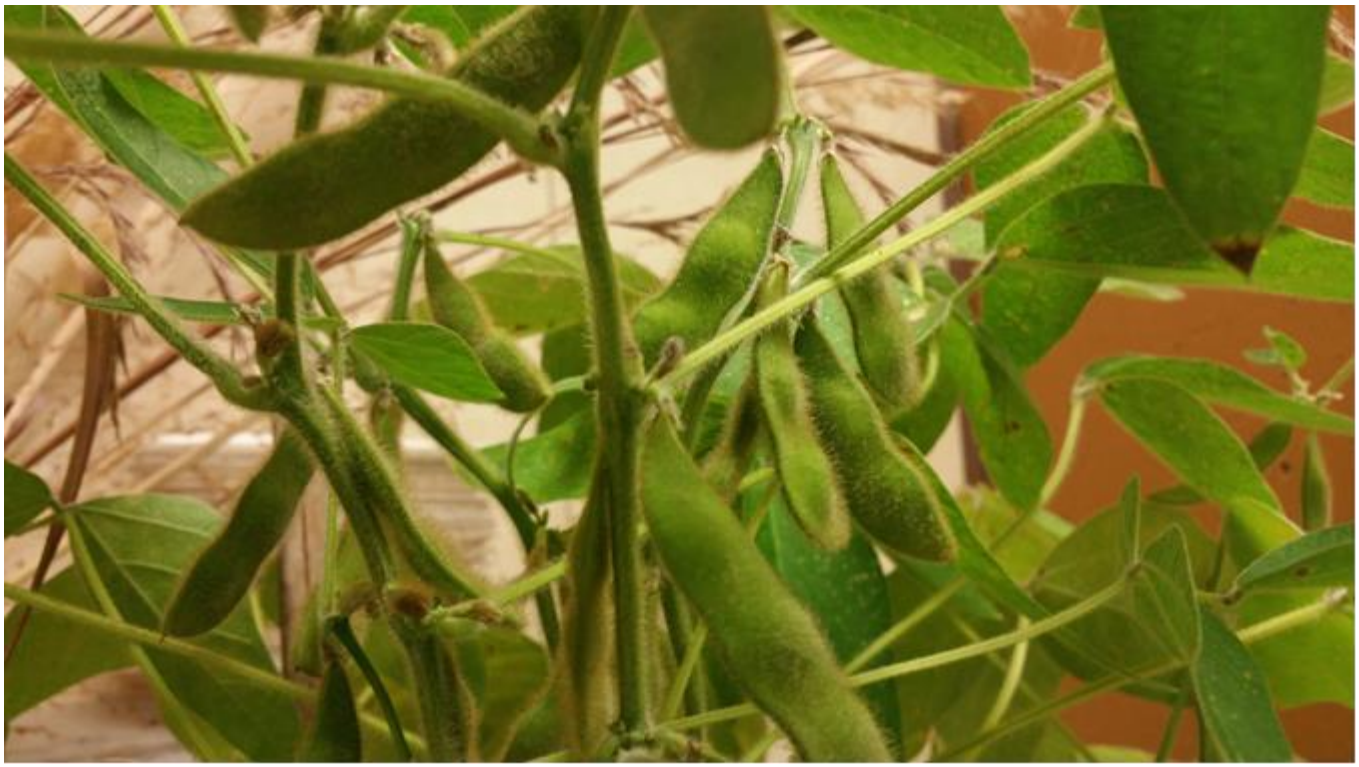

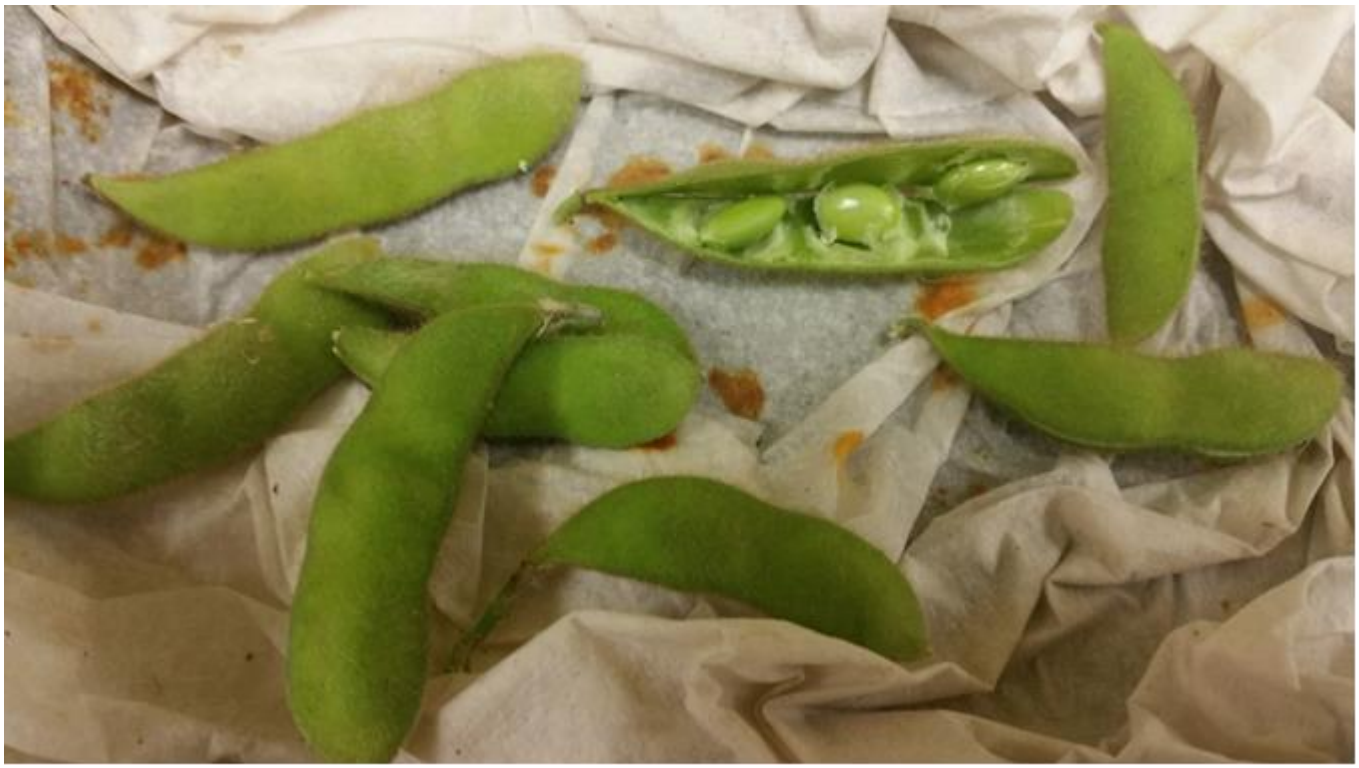

TWO PARTS. For both corn and soybean, reproductive developmental stages are identified by both a numerical stage (R1, R2….etc.) and a descriptive stage. Give the correct **reproductive developmental stage** for the plants shown using EITHER the appropriate numerical or descriptive stage.

b. The reproductive stage for the corn plant is: _____.
(numerical OR descriptive)

b. The reproductive stage for the soybean plant is _____.
(numerical OR descriptive)

List both answers in correct order.

EQUIPMENT

35.

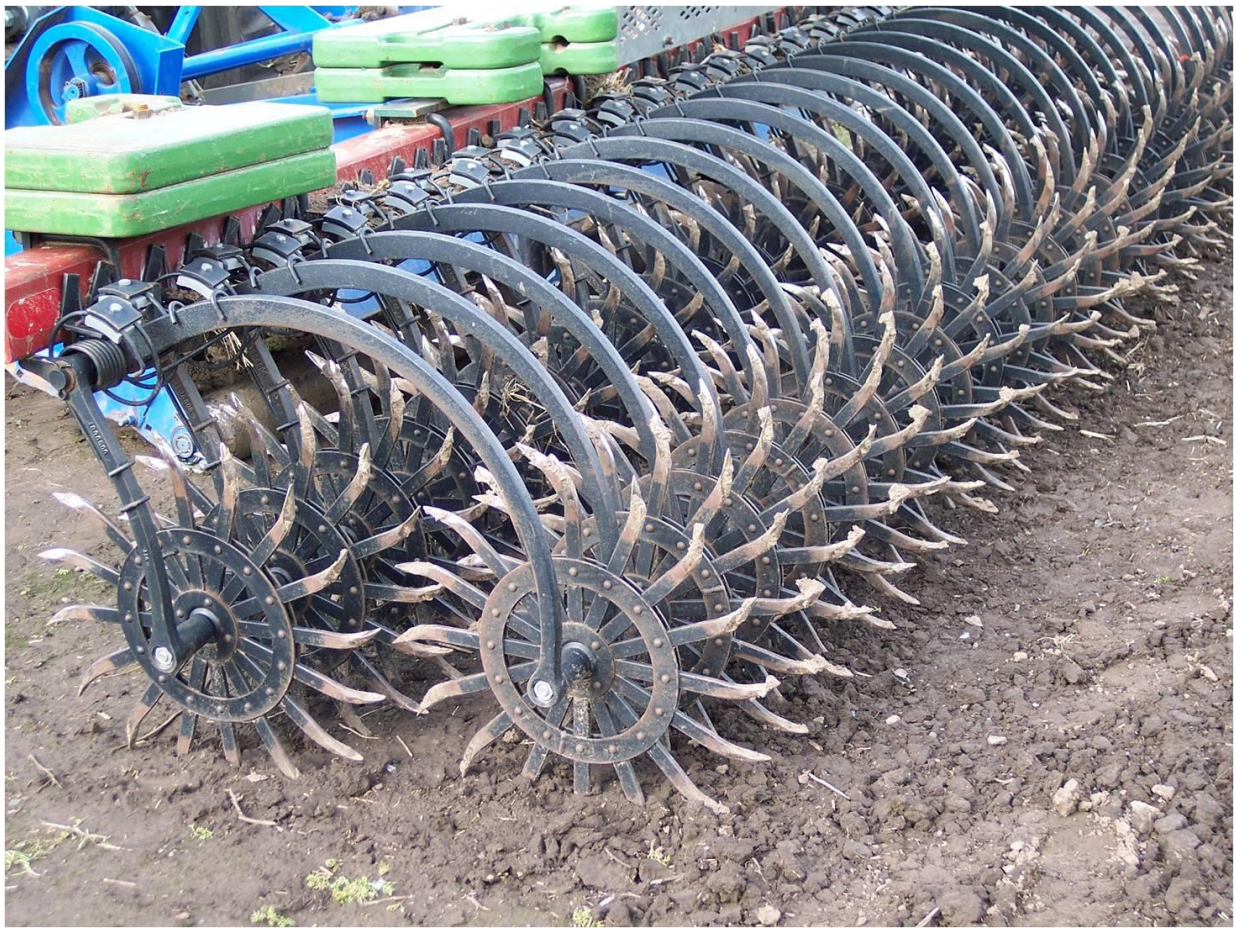

This piece of equipment is a (an)_____.

VEGETATIVE WEED ID

36.

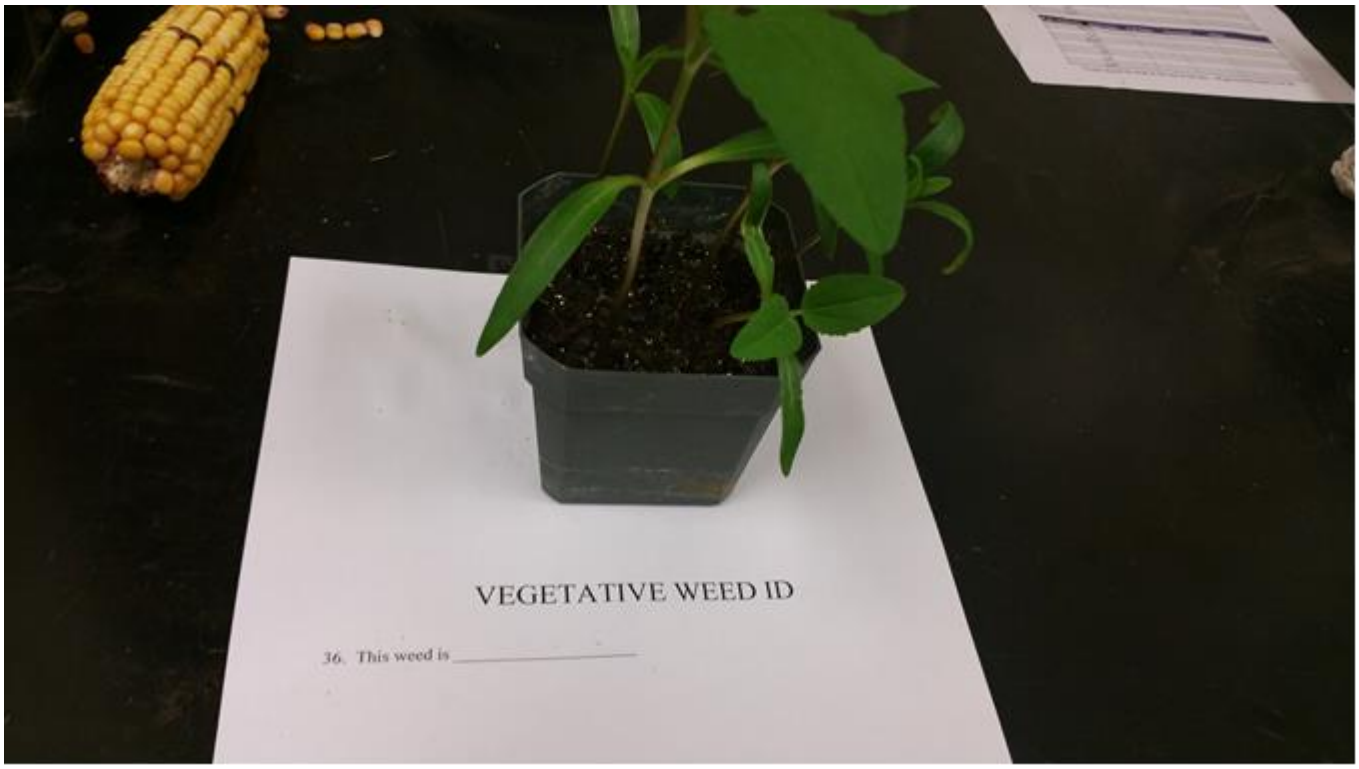

This weed is _____

SOIL PROPERTIES

37. Which of the soils on display has the highest silt content? (you may do texture by feel – water and towels provided)

Answer: Soil A, Soil B, or Soil C

NATIVE RANGE - LEGUME FORBS

38.

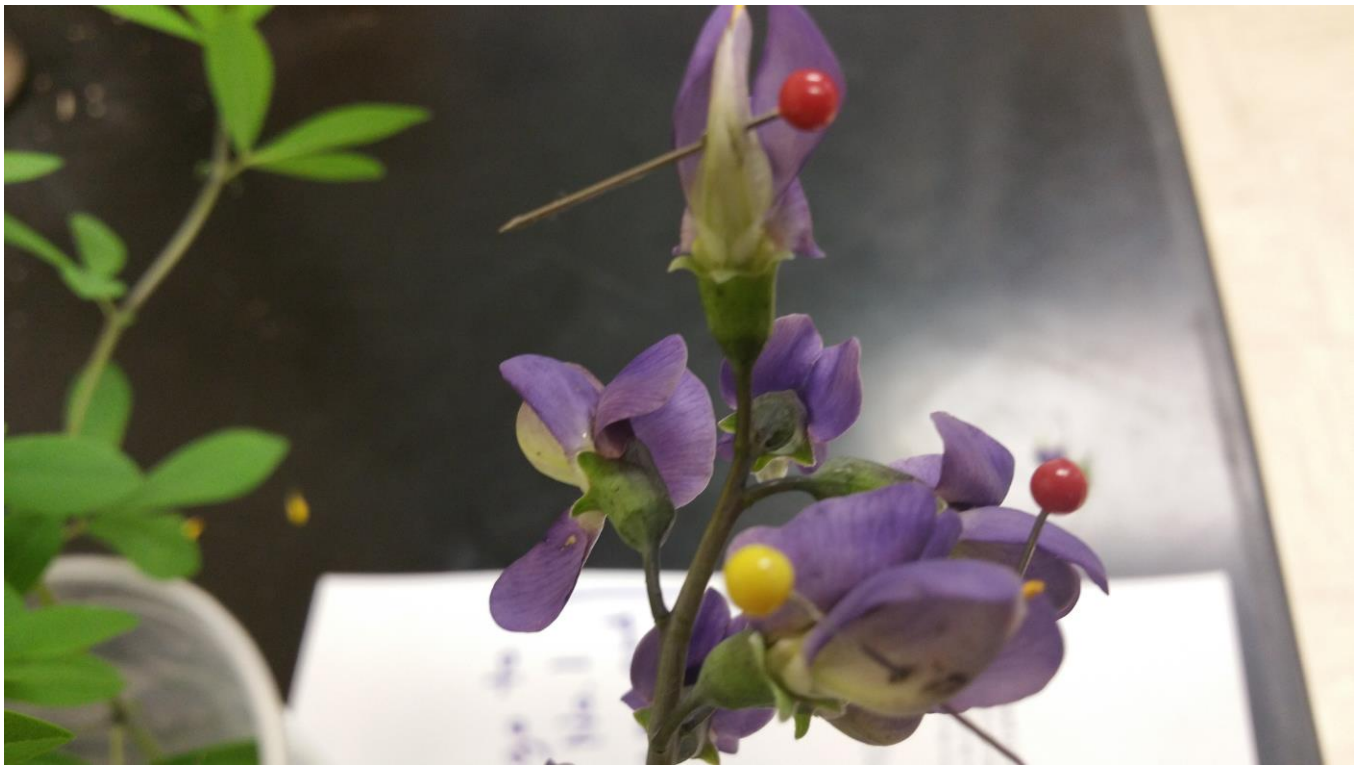

The plant shown here is wild indigo, a native forb found in the tall grass prairie. We can tell it is from the legume family as it has the typical flower structure of legumes with three different shaped petals that we give specific names. What is the name of the petal marked by the pins? **(2 points)**

A. banner
B. wing
C. sepal
D. bract
E. keel

1. a. coleoptile b. hypocotyl
2. yellow nutsedge
3. D. Iron
4. D
5. a. flowering b. boot
6. C. wheat scab
7. D. alfalfa weevil
8. C. sidewall compaction
9. common ragweed
10. a. C b. B
11. B. bacterial blight of soybean
12. A. rhizome
13. E. aphid
14. B. prussic acid poisoning
15. a. little bluestem b. rye
16. E.
17. yellow foxtail
18. 4
19. a. CAUTION b. 3

20. a. 0.2 gpm b. 110°
21. silt loam
22. B. simple, opposite
23. B. barley yellow dwarf virus
24. a. V3 b. V1
25. B. TIR1 Auxin receptor (dicamba)
26. E. European corn borer
27. C. Gibberella stalk rot
28. C. they are all noxious
29. a. B. raceme b. D. silique
30. cotton picker
31. C. pinnate
32. E. all of the above
33. F. mesocotyl
34. a. R1 or silking b. R5 or R6 or beg. Seed full Seed
35. rotary hoe
36. cocklebur (common cocklebur)
37. C. (soil C)
38. E. keel (2 pt)